Maths

Addition and Subtraction

Add by Counting On

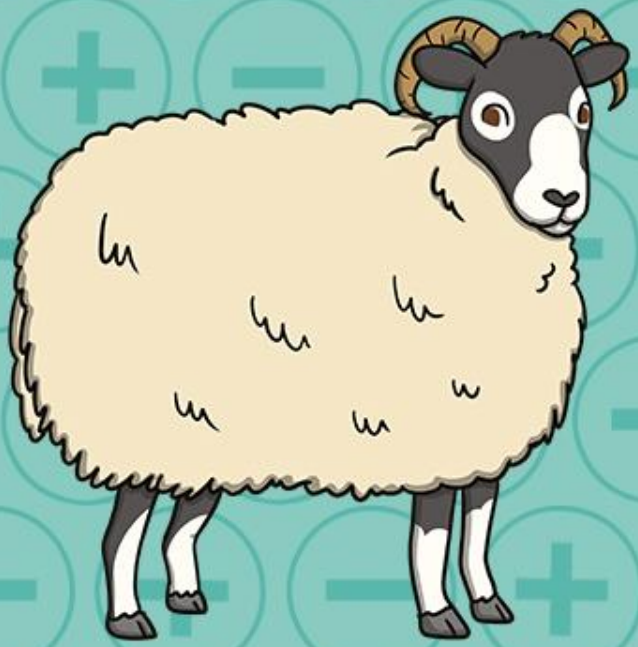

twinkl

twinkl Quality Standard Approved

Aim

- To add by counting on.

Success Criteria

- I can start and stop in different places when I count.
- I can count on from the first number.
- I can keep track of how many I have counted on.

twinkl.com

Remember It

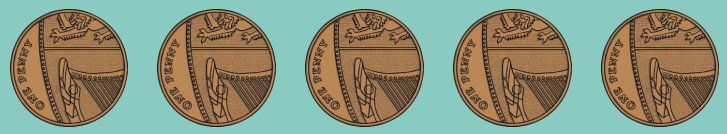

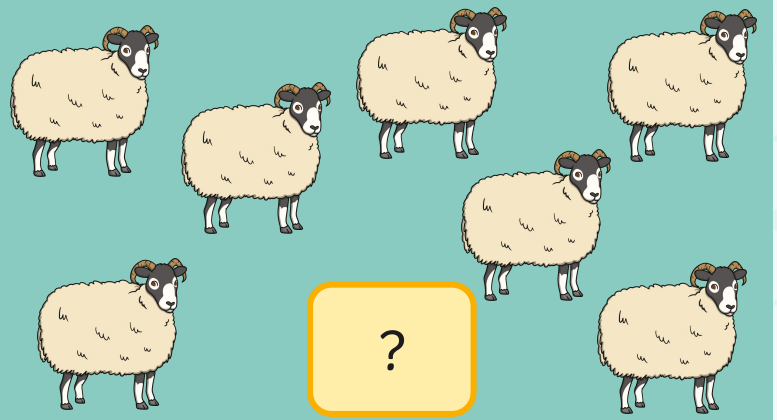

Match up the representations and numerals.

For the numerals that don't have a match,
draw a representation to go with them.

9 7 4 5

?

?

twinkl.com

Piggy Bank

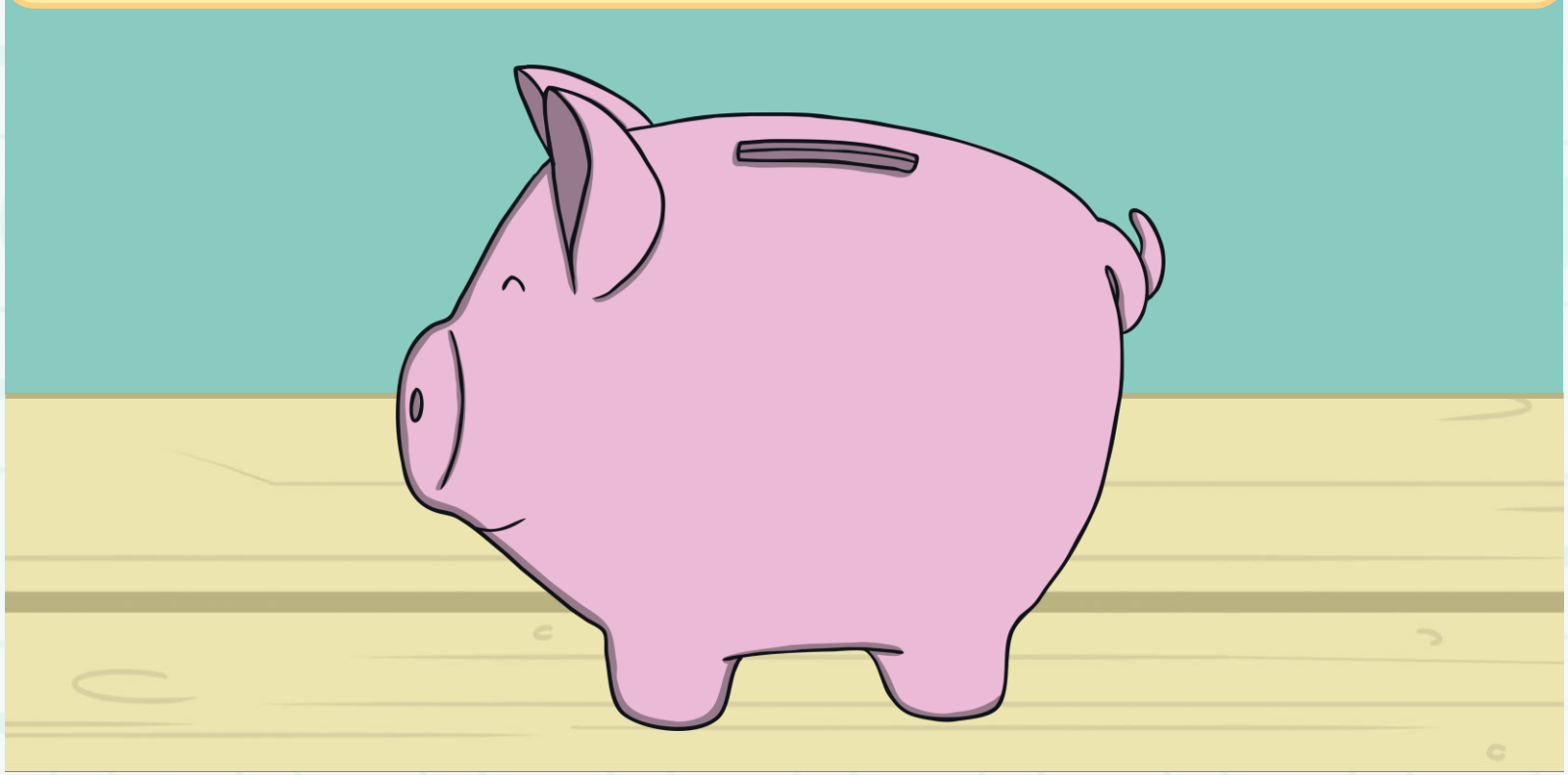

Whole Class

How much money is in the piggy bank?
Can you count on as the pennies go in to find the new amount?

twinkl.com

Piggy Bank

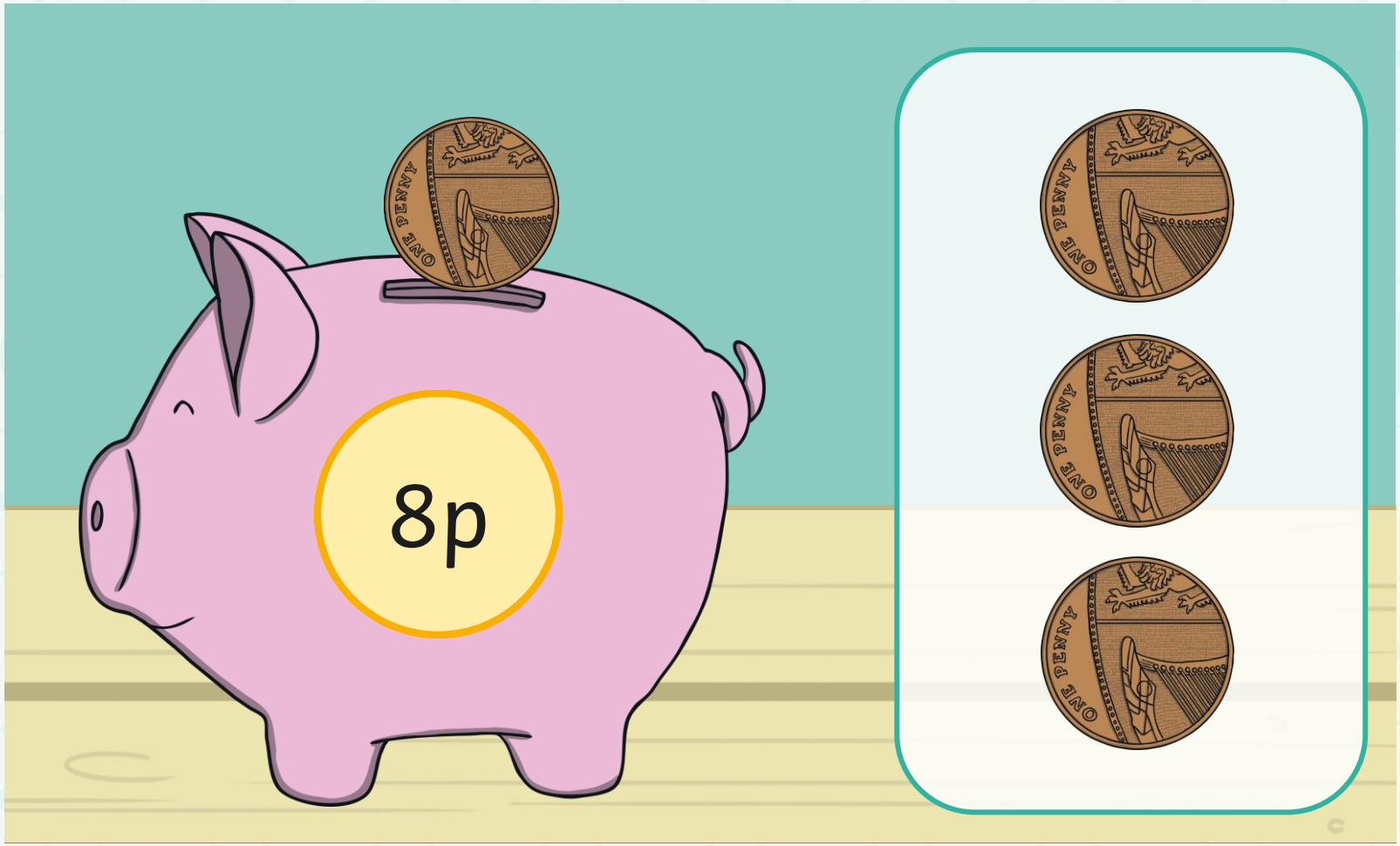

Whole Class

twinkl.com

Piggy Bank

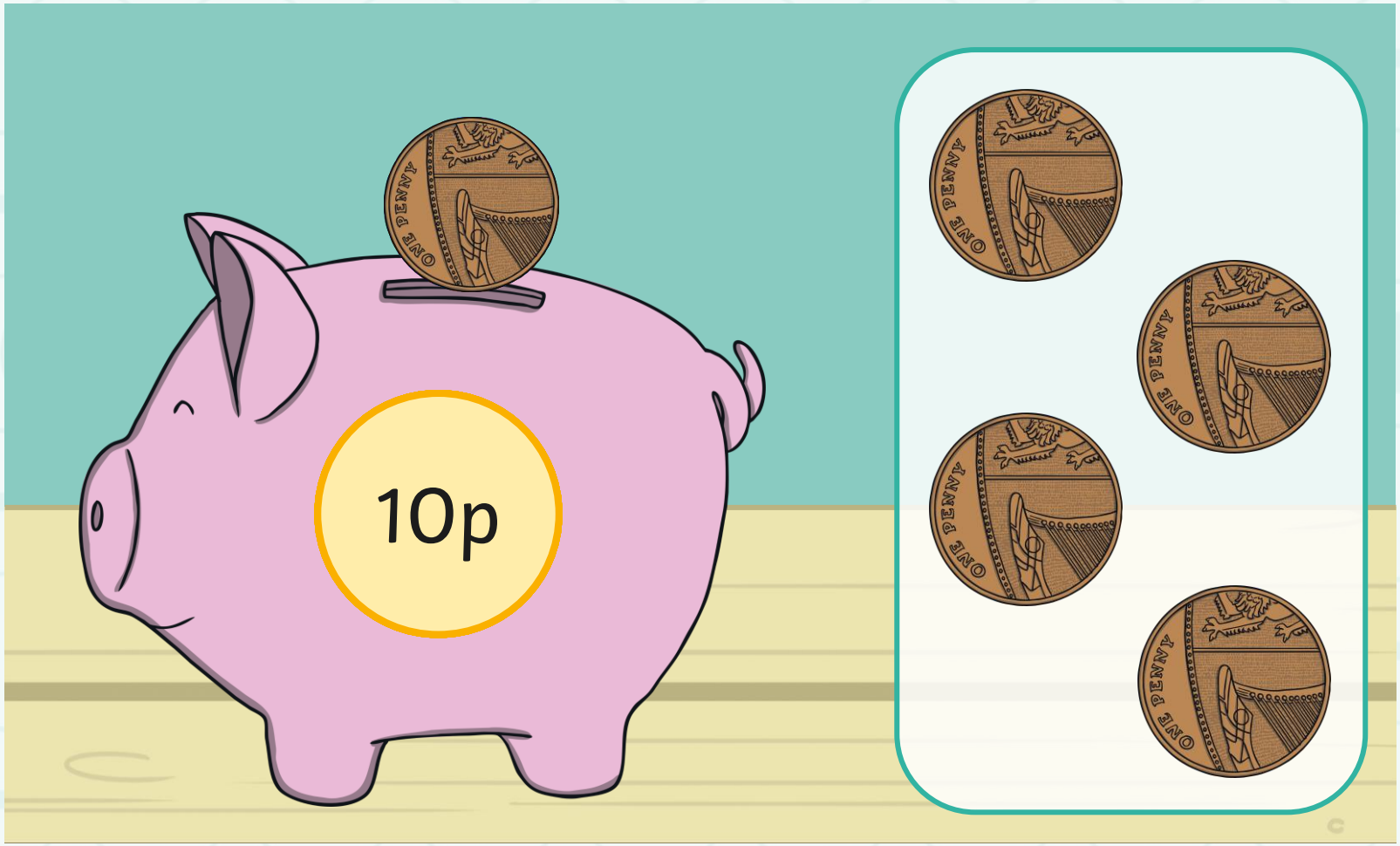

Whole Class

twinkl.com

Piggy Bank

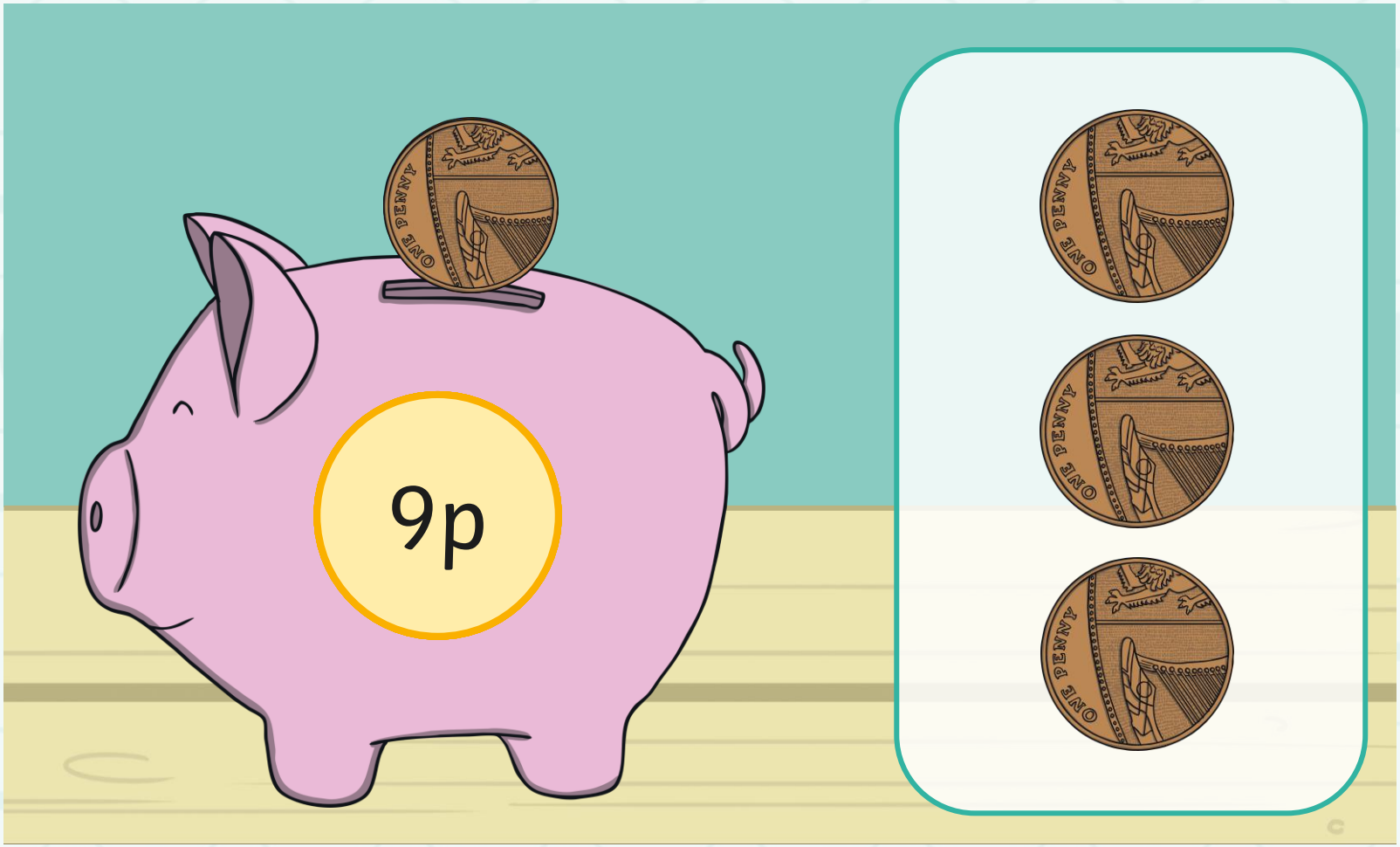

Whole Class

twinkl.com

Help!

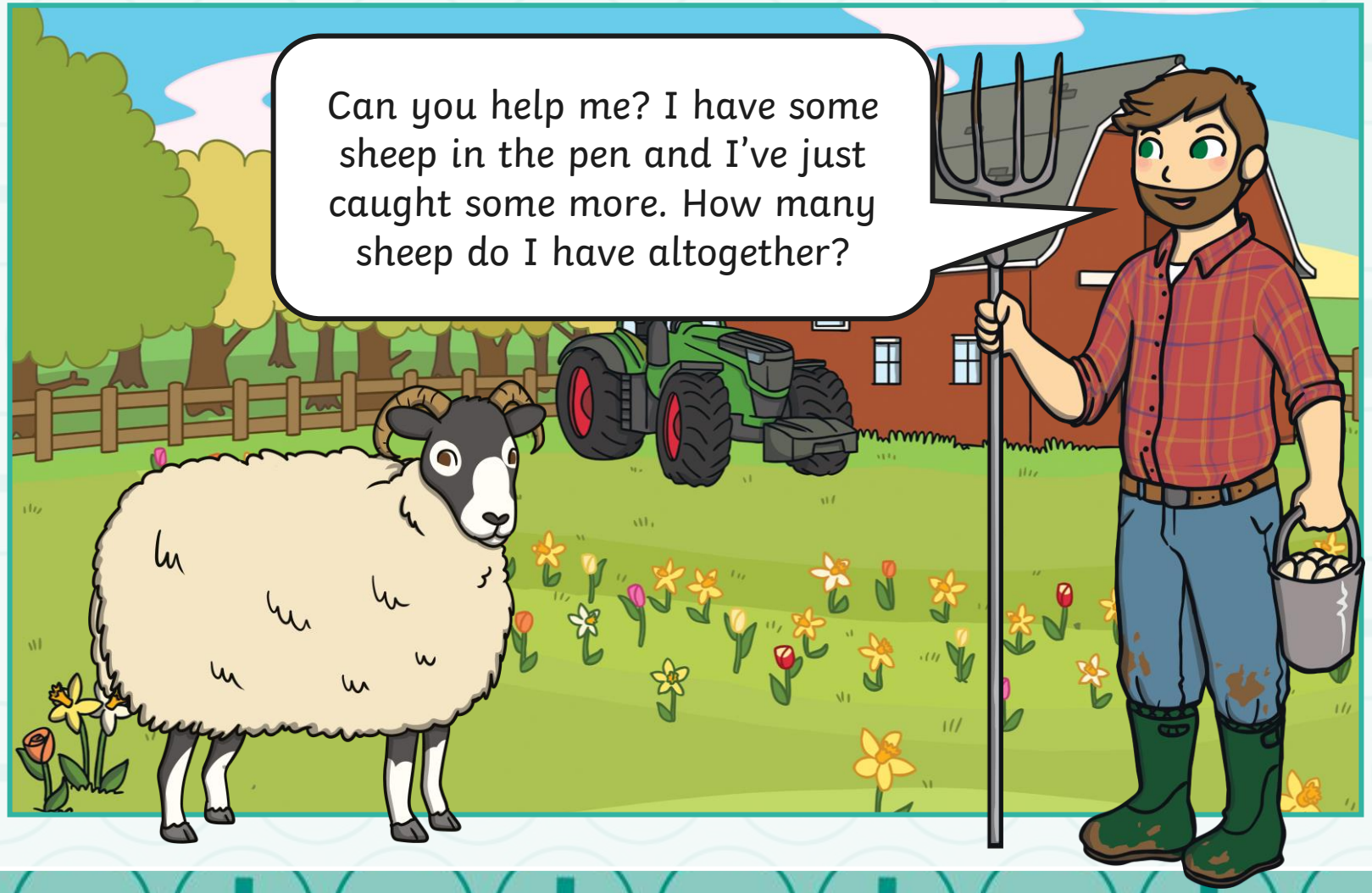

Whole Class

twinkl.com

Help!

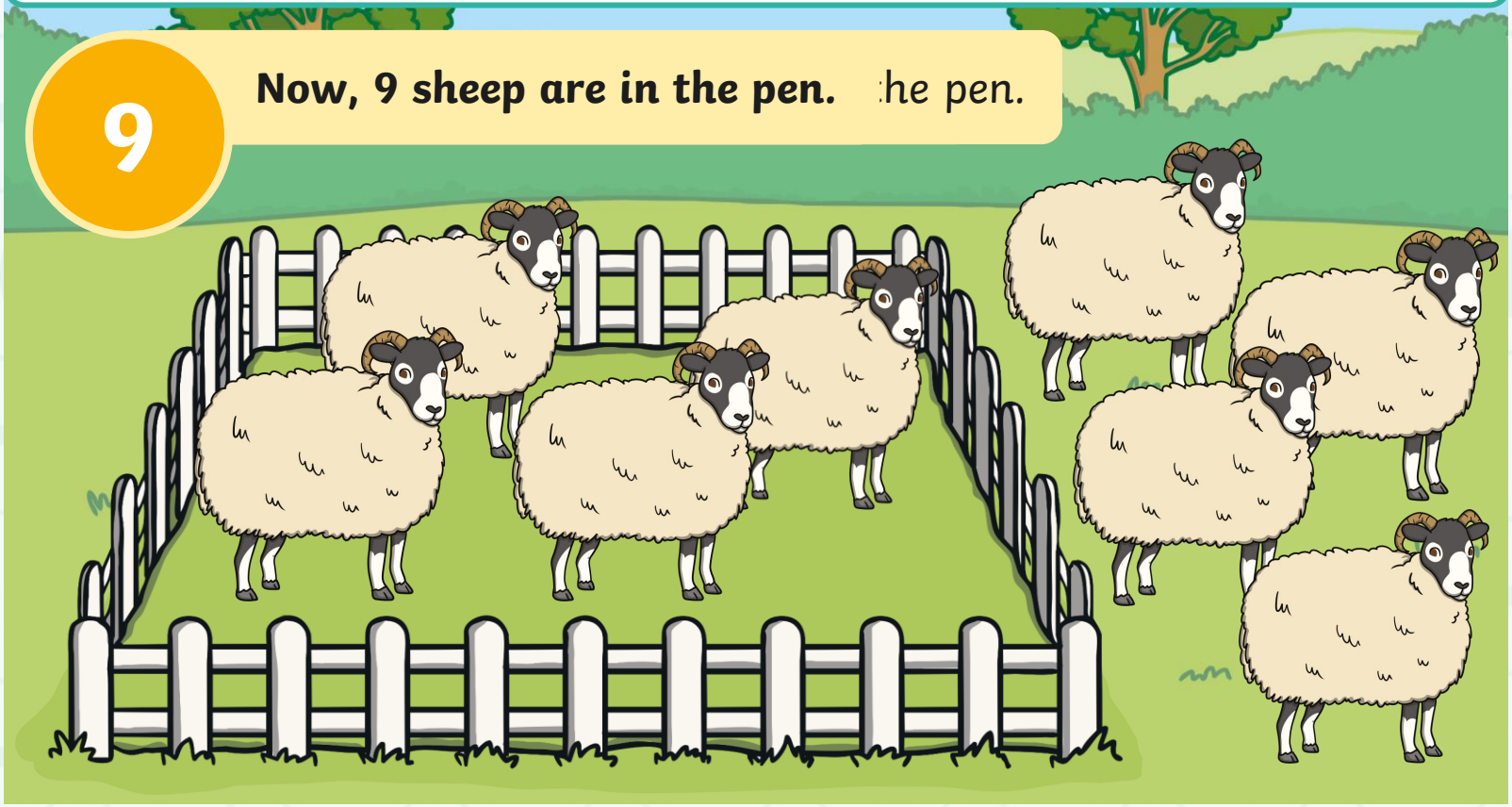

Whole Class

Can you help Farmer James by counting on as the sheep go in the pen?

twinkl.com

Help!

Whole Class

The farmer had 5 sheep and he found 4 more.
What might that look like?

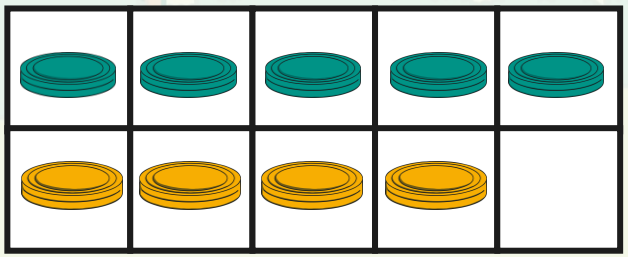

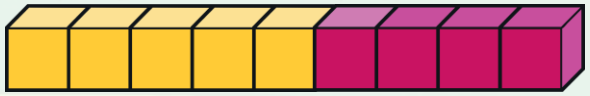

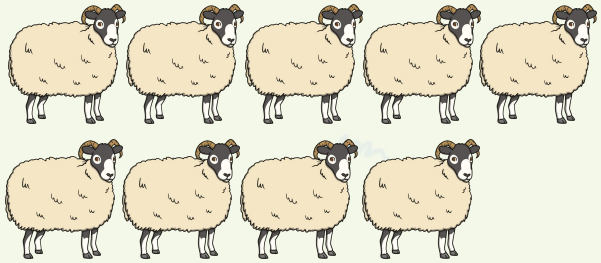

$$5 + 4 = 9$$

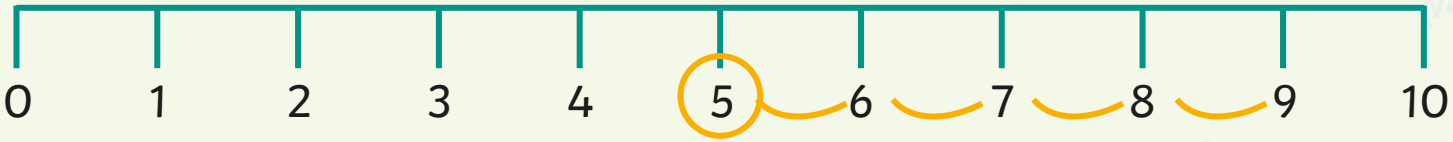

Which do you find helpful? Explain why.

twinkl.com

And Again!

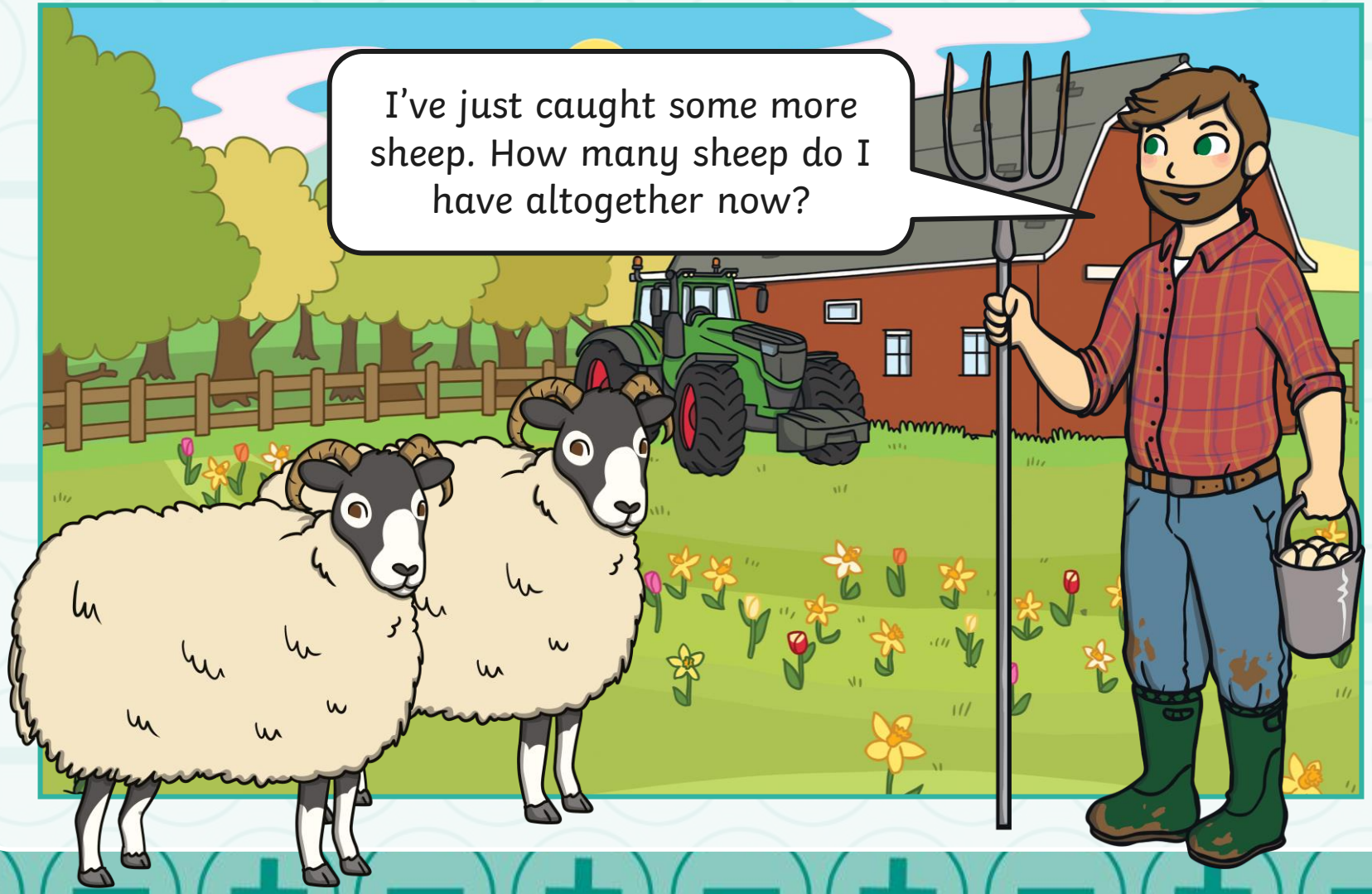

twinkl.com

And Again!

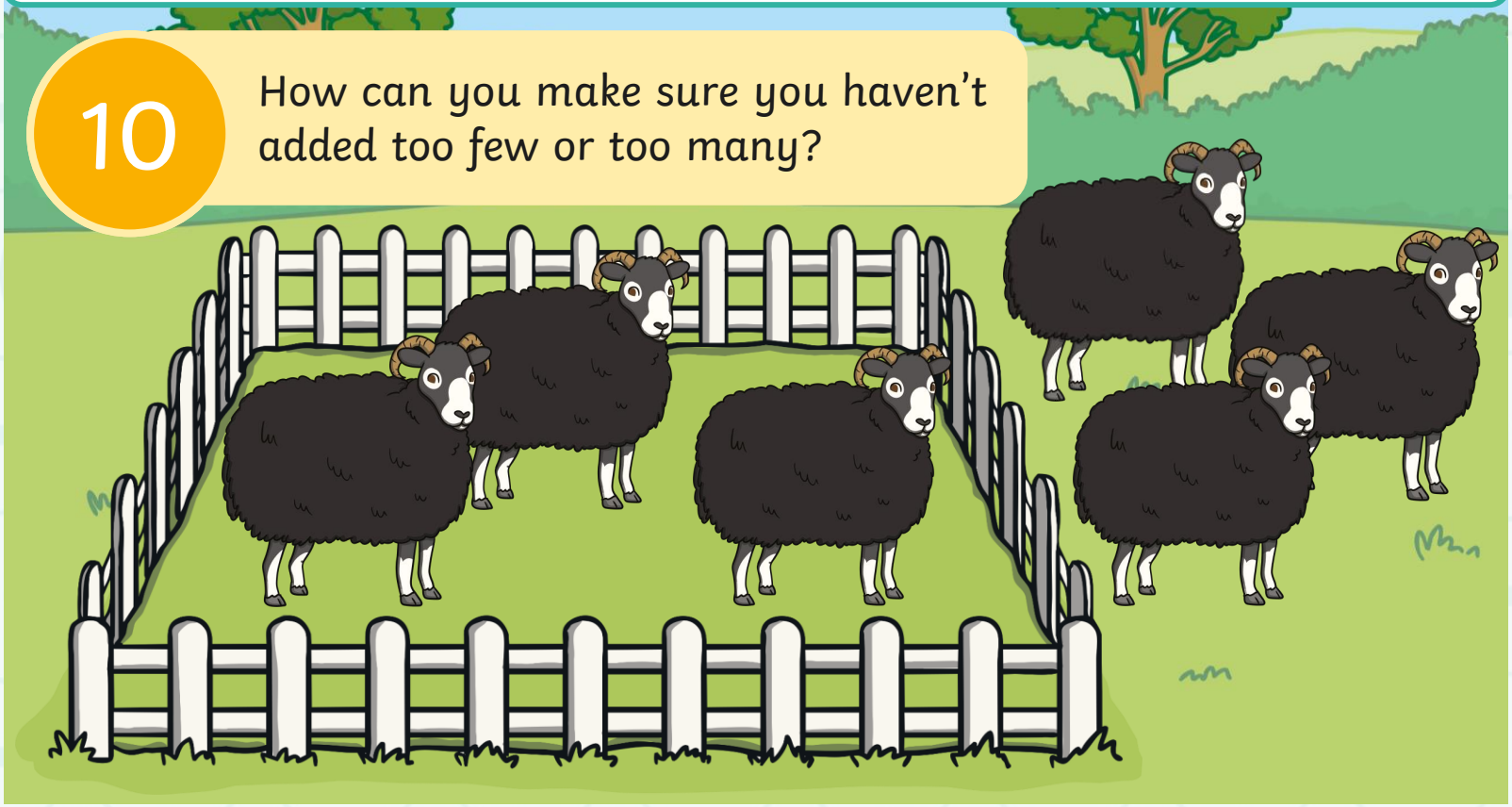

Can you help Farmer James by counting on as the sheep go in the pen?

twinkl.com

And Again!

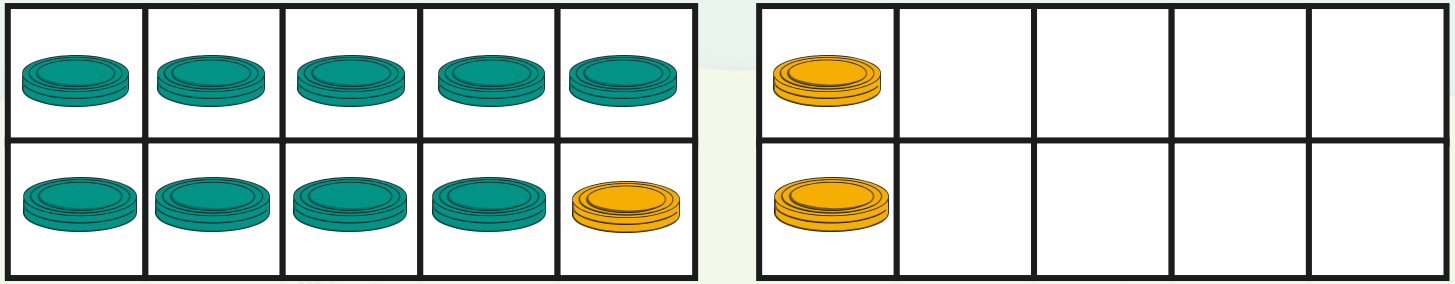

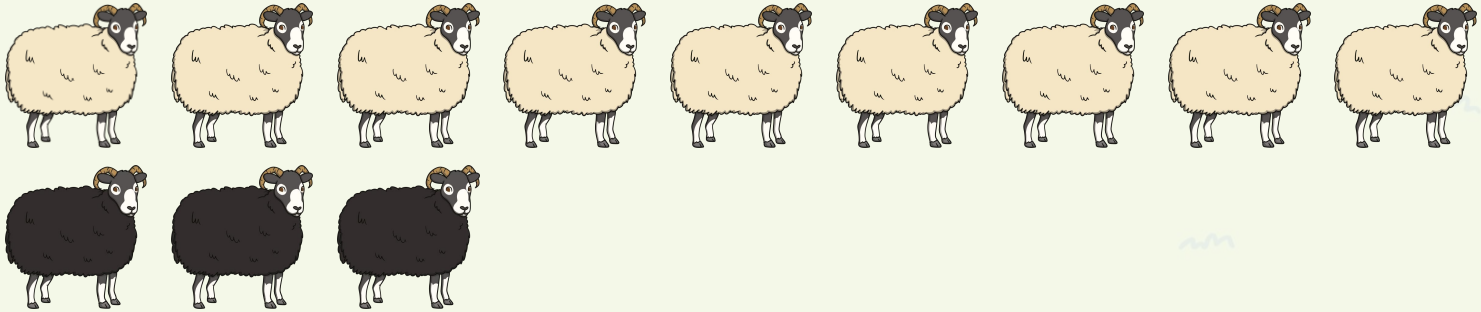

The farmer had 9 sheep and he found 3 more.
What might that look like?

twinkl.com

And Again!

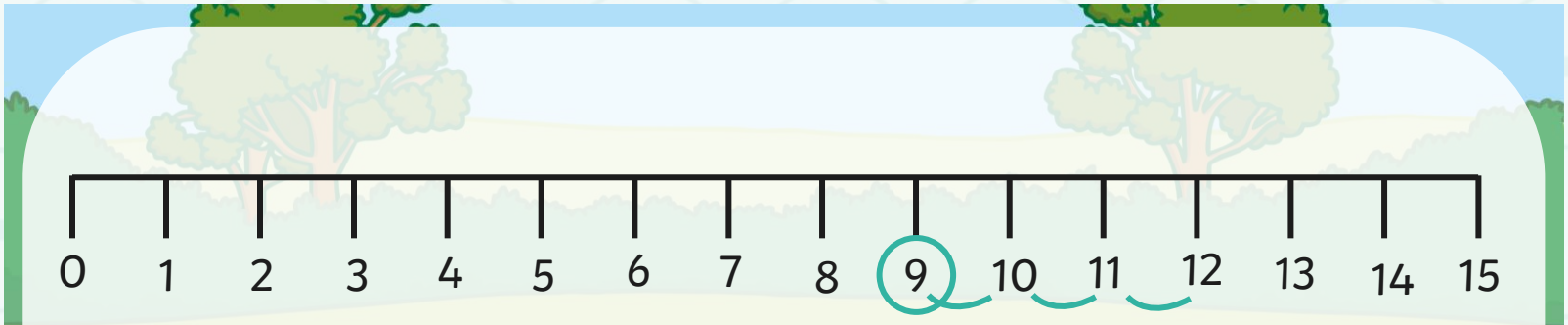

9 + 3 = 12

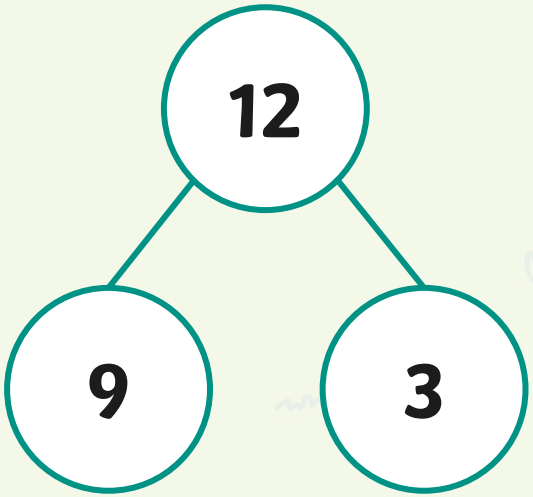

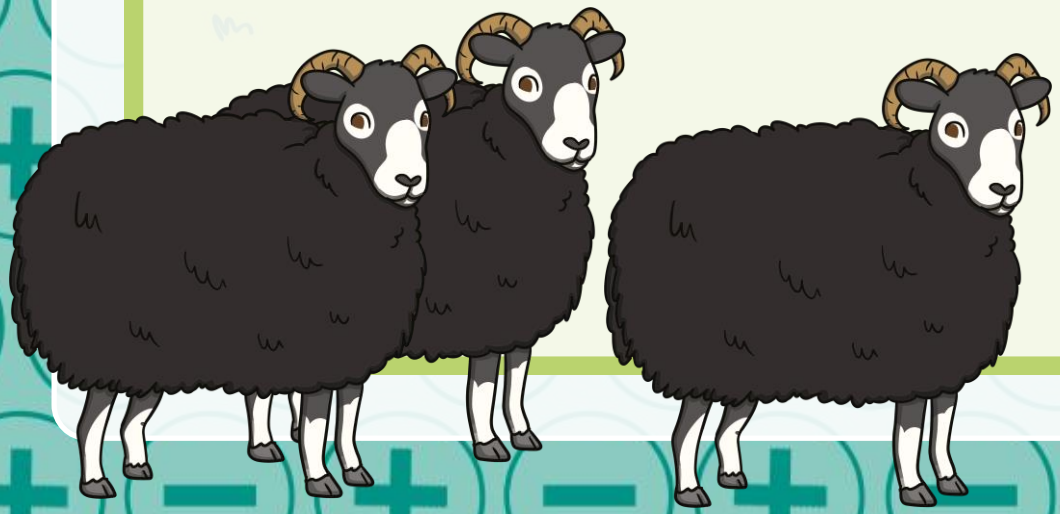

twinkl.com

And Again!

9	+	3	=	12

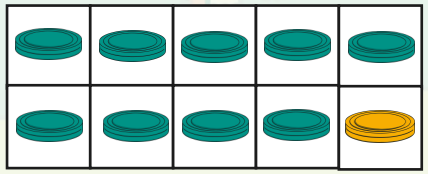

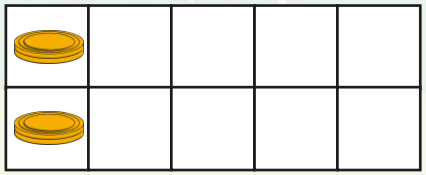

12	
9	3

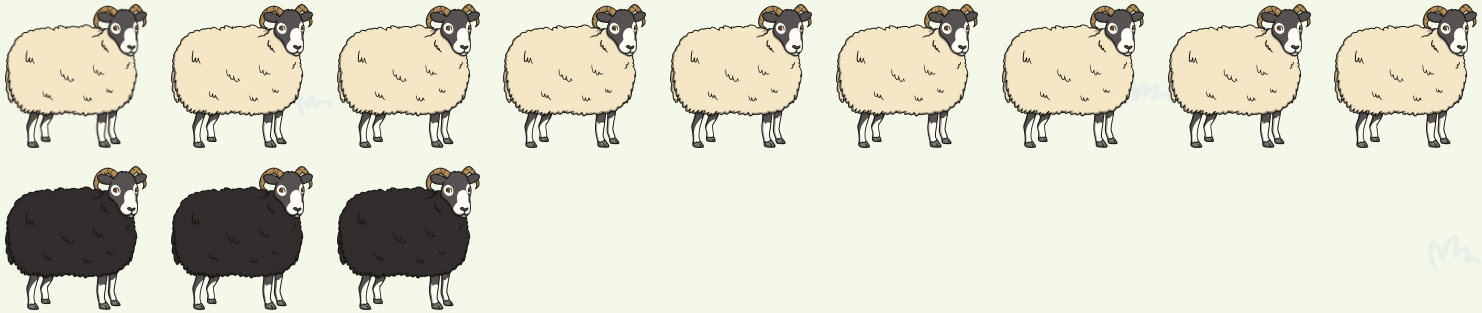

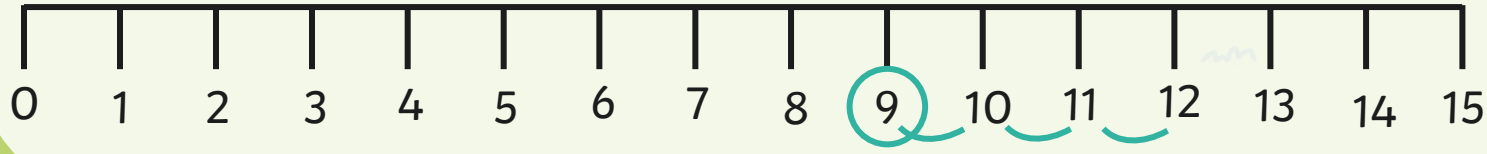

twinkl.com

And Again!

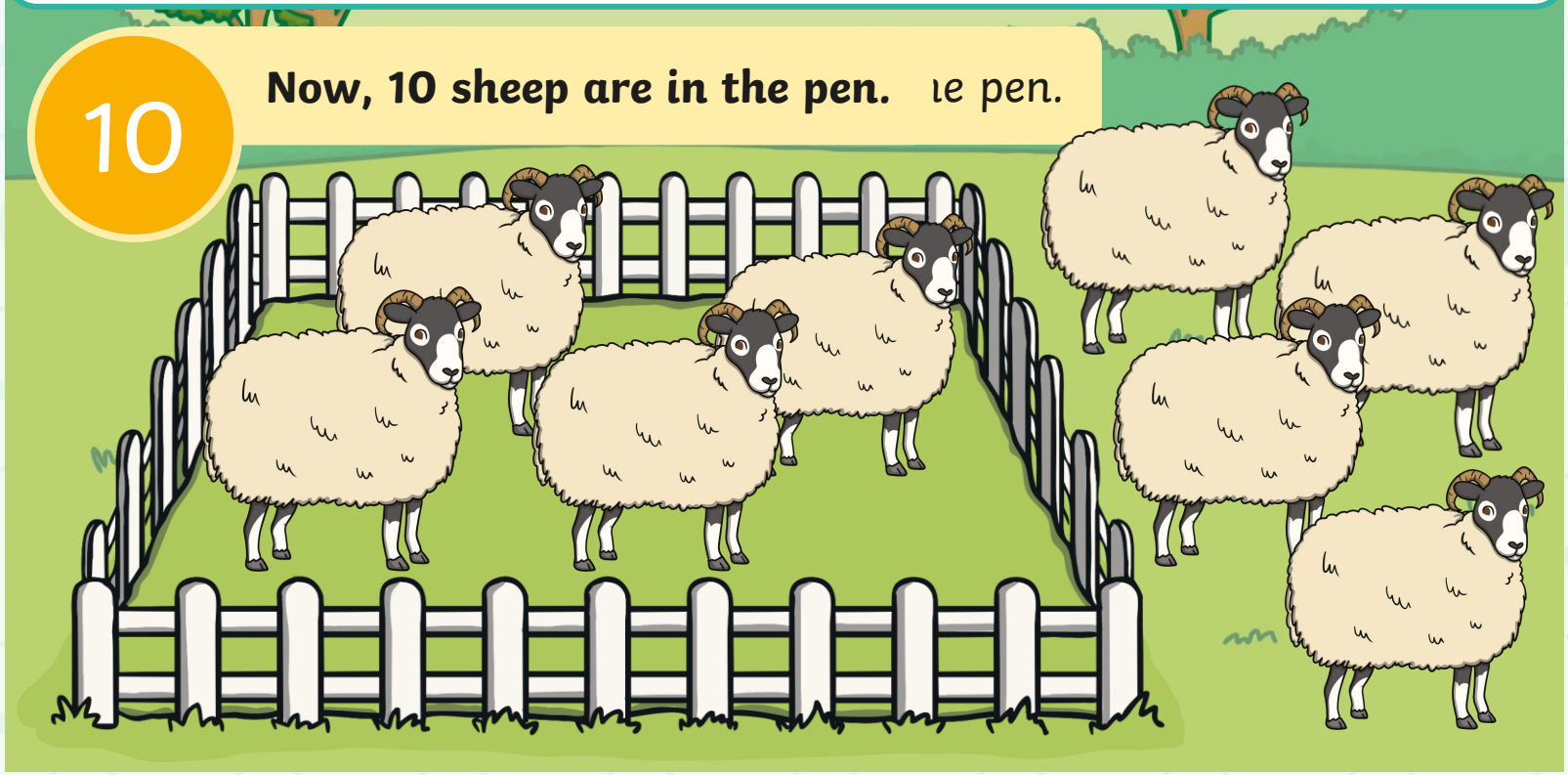

He's found some more sheep!
Can you help Farmer James by counting on as the sheep go in the pen?

twinkl.com

And Again!

How many different ways can you find to represent 6 sheep and 4 more sheep?

6 + 4 = 10

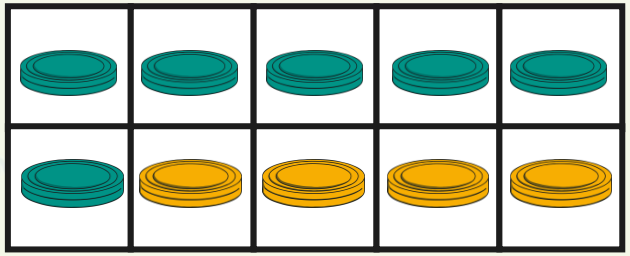

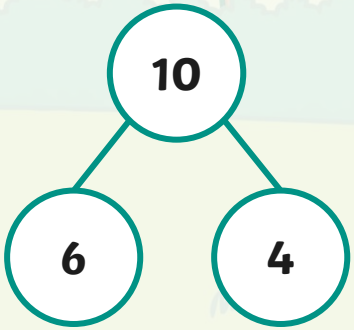

10	
6	4

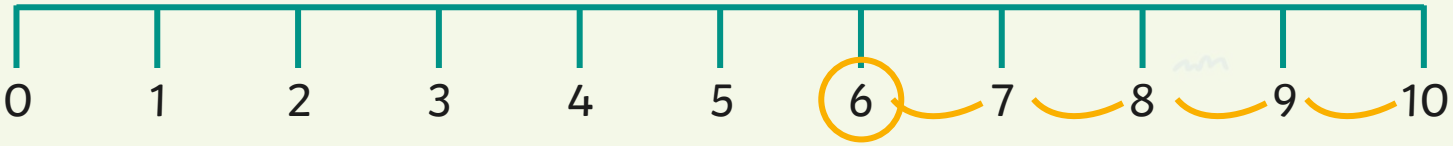

twinkl.com

Sheep in a Pen

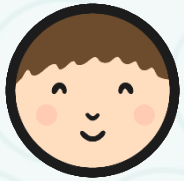

Now, complete your Sheep in a Pen Activity Sheet.
Count on to add the extra sheep to the number already in each pen.

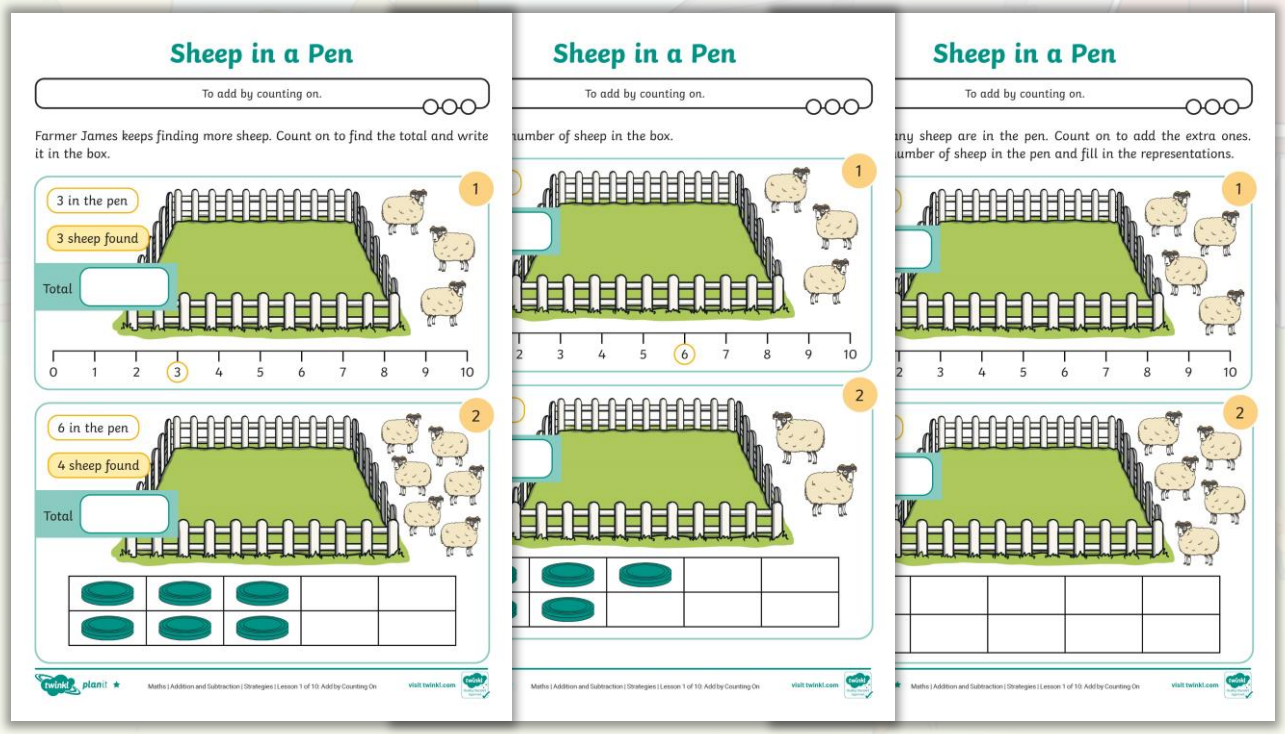

Sheep in a Pen

To add by counting on.

Farmer James keeps finding more sheep. Count on to find the total and write it in the box.

1

3 in the pen

3 sheep found

Total

0 1 2 3 4 5 6 7 8 9 10

2

6 in the pen

4 sheep found

Total

Sheep in a Pen

To add by counting on.

umber of sheep in the box.

1

2 3 4 5 6 7 8 9 10

2

Sheep in a Pen

To add by counting on.

ny sheep are in the pen. Count on to add the extra ones. umber of sheep in the pen and fill in the representations.

1

2 3 4 5 6 7 8 9 10

2

twinkl.com

Diving into Mastery

Dive in by completing your own activity!

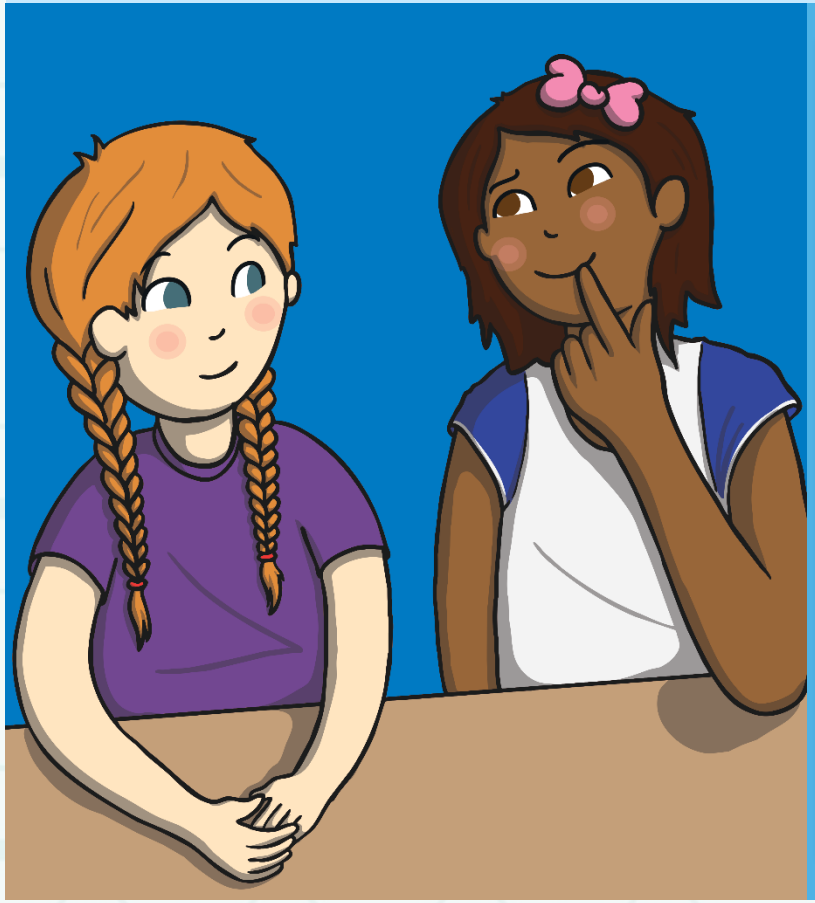

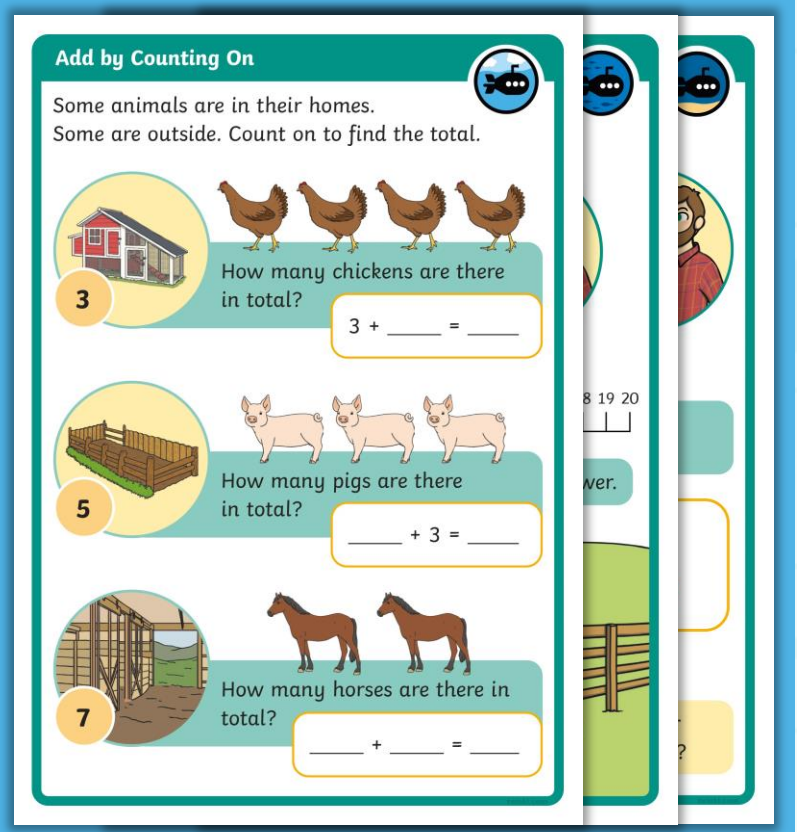

Add by Counting On

Some animals are in their homes.
Some are outside. Count on to find the total.

3

How many chickens are there in total?

3 + _____ = _____

5

How many pigs are there in total?

_____ + 3 = _____

7

How many horses are there in total?

_____ + _____ = _____

twinkl.com

How Many?

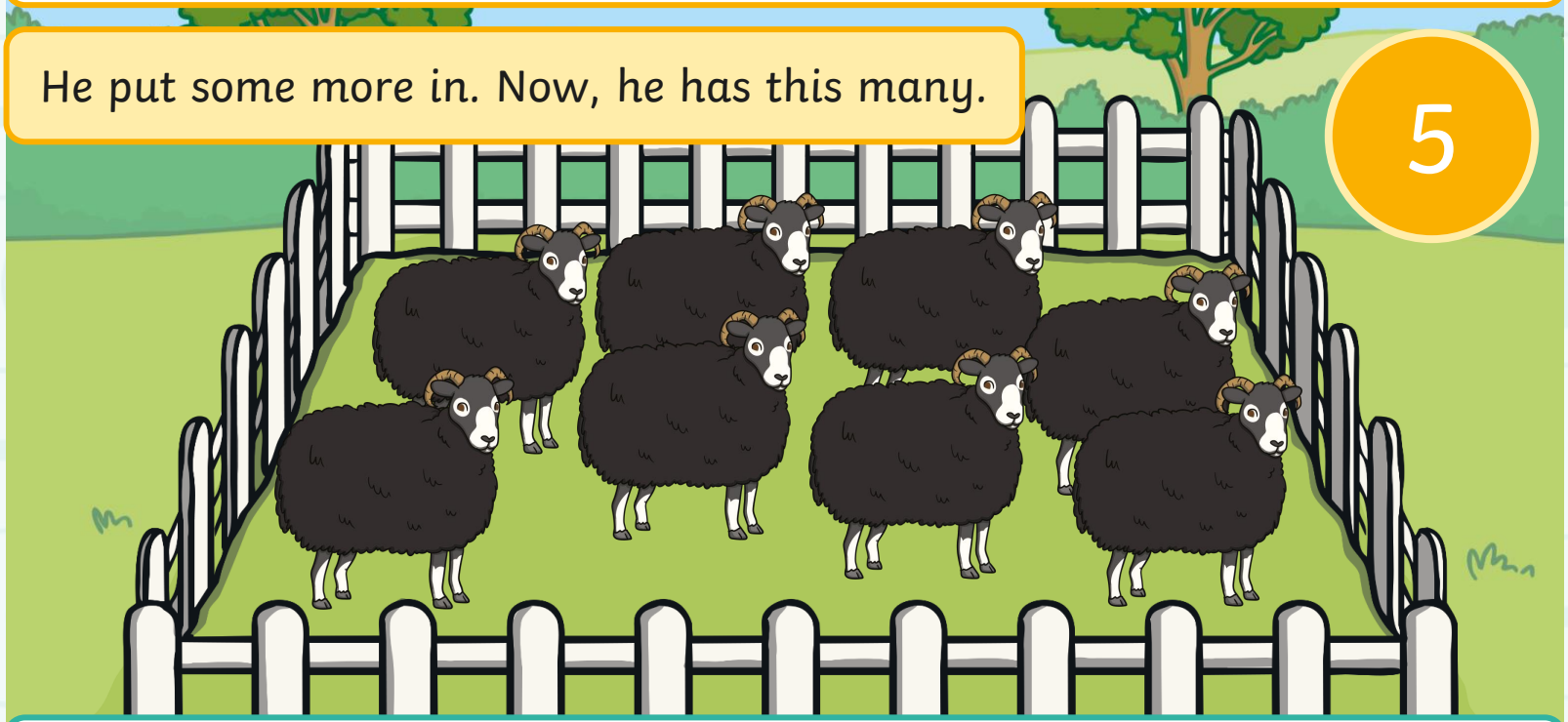

Farmer James had 5 sheep in the pen.

He put some more in. Now, he has this many.

How many more sheep did he find? Explain how you know.

twinkl.com

How Many?

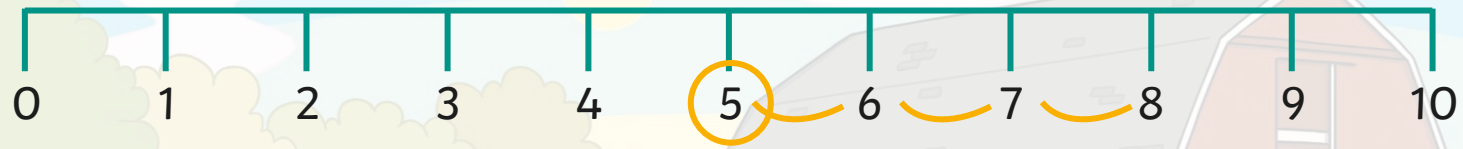

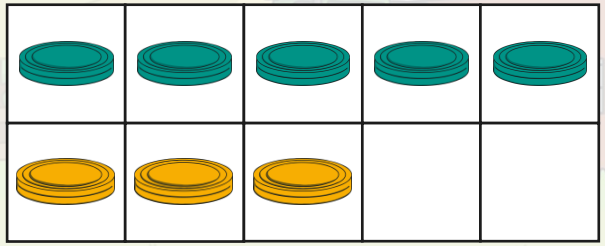

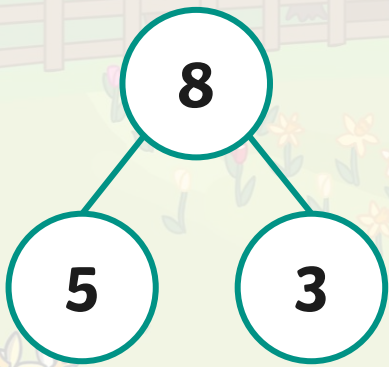

He found 3 more sheep.

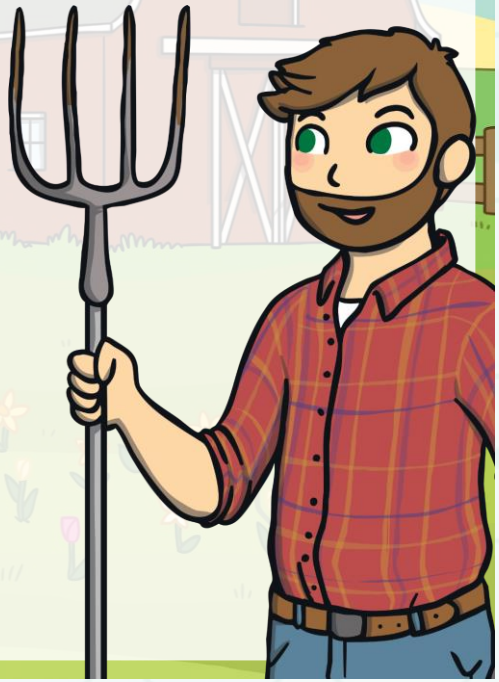

twinkl.com

Aim

- To add by counting on.

Success Criteria

- I can start and stop in different places when I count.
- I can count on from the first number.
- I can keep track of how many I have counted on.

twinkl.com

twinkl

twinkl
Quality Standard
Approved