Half Past - Fill in The Blanks

I can use a clock to tell the time to half past the hour.

Fill in the number to complete the time. The first has been done for you.

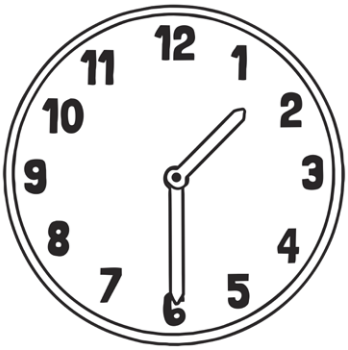

half past __1__

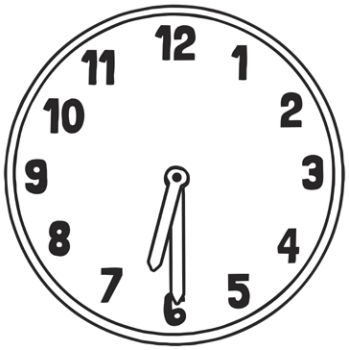

half past _____

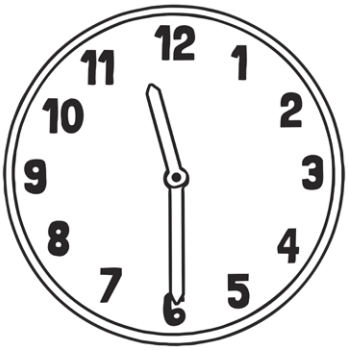

half past _____

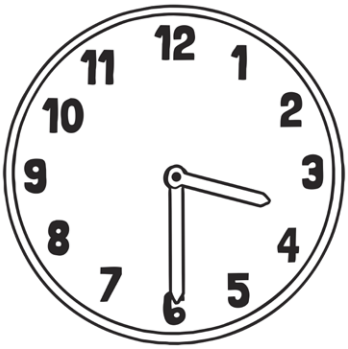

half past _____

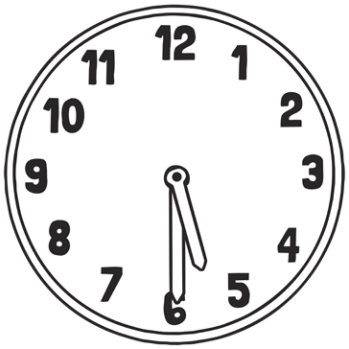

half past _____

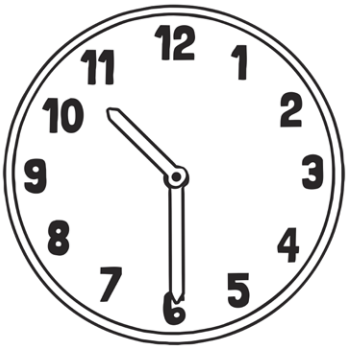

half past _____

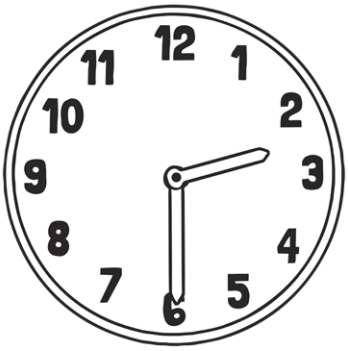

half past _____

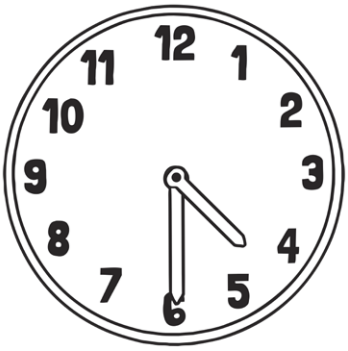

half past _____

Half Past - Fill in The Blanks **Answers**

I can use a clock to tell the time to half past the hour.

Fill in the number to complete the time. The first has been done for you.

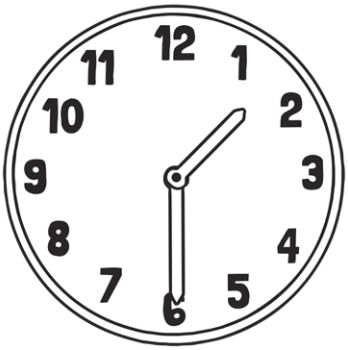

half past __1__

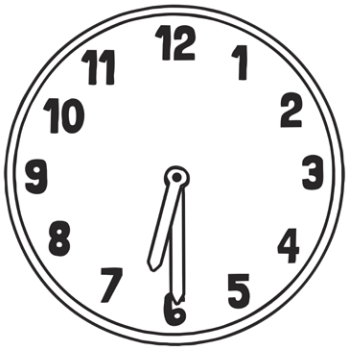

half past __6__

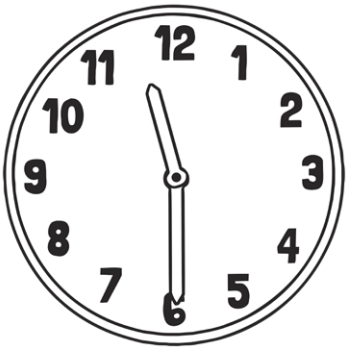

half past __11__

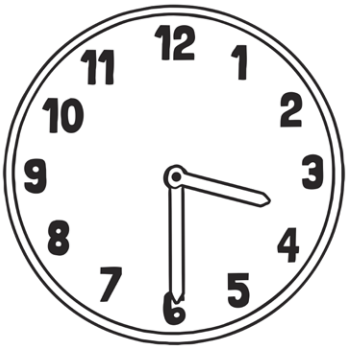

half past __3__

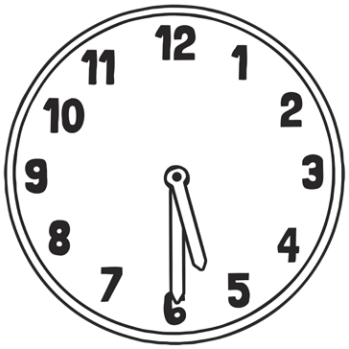

half past __5__

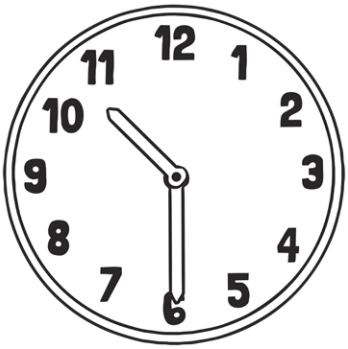

half past __10__

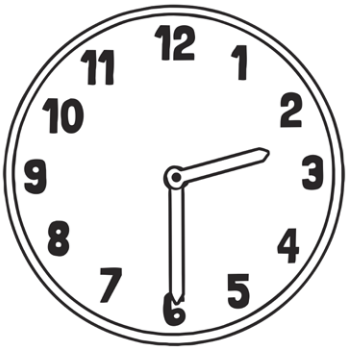

half past __2__

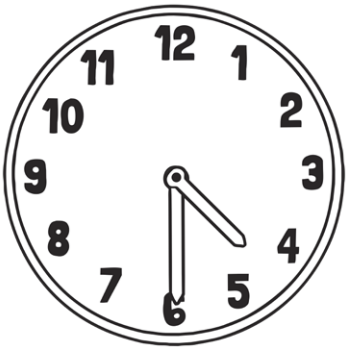

half past __4__