Clock Hands

I can draw hands on a clock to show o'clock times and half past times.

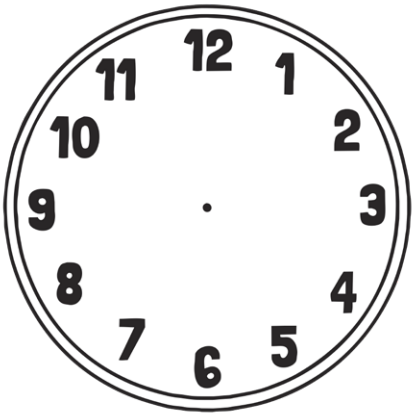

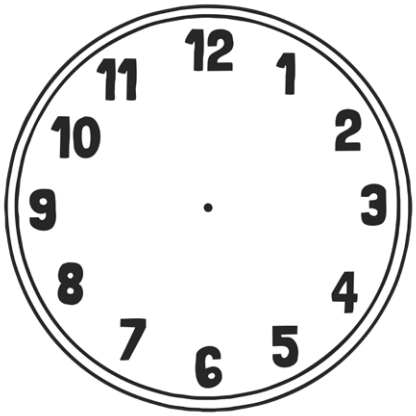

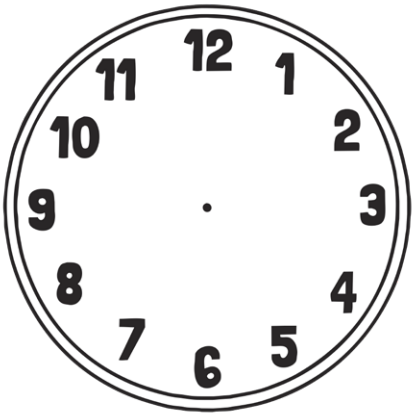

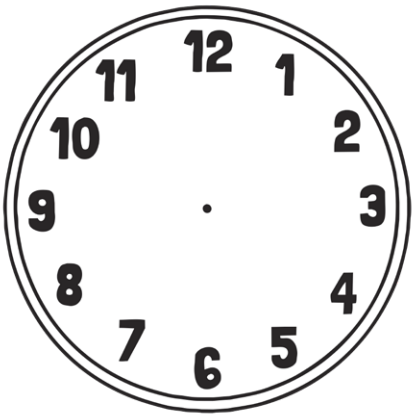

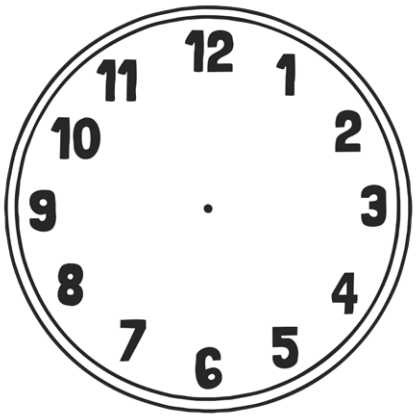

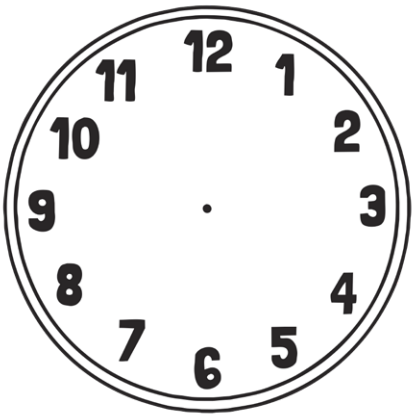

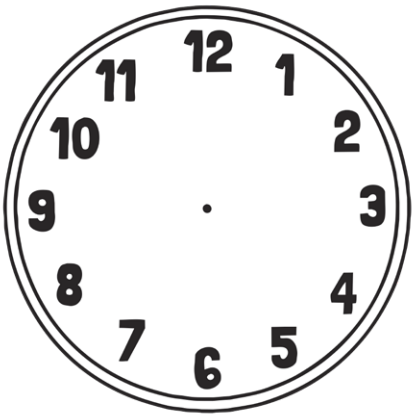

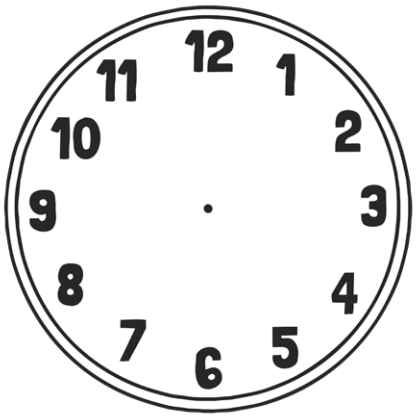

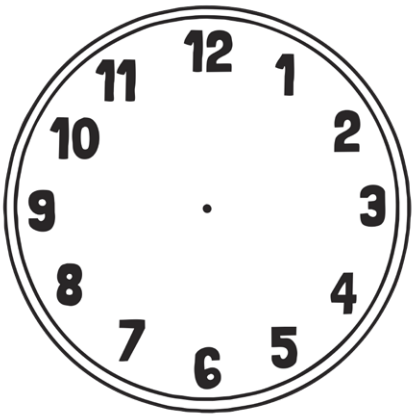

Listen to the instructions and draw the clock hands to show the times.

Clock Hands

I can draw hands on a clock to show o'clock times and half past times.

Draw the clock hands to show the times.

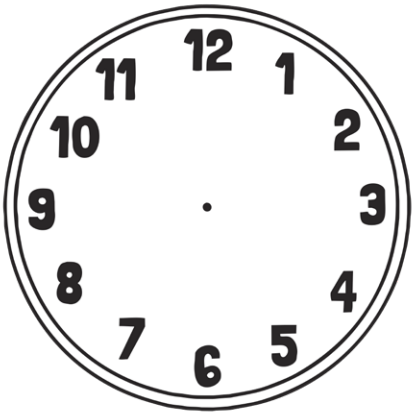

1 o'clock

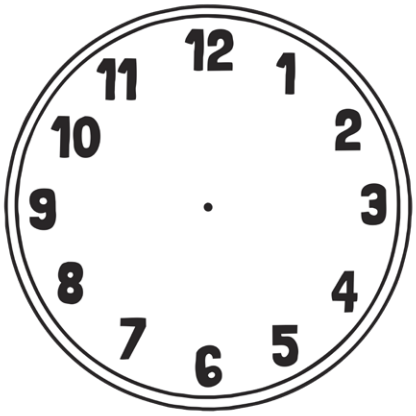

half past 3

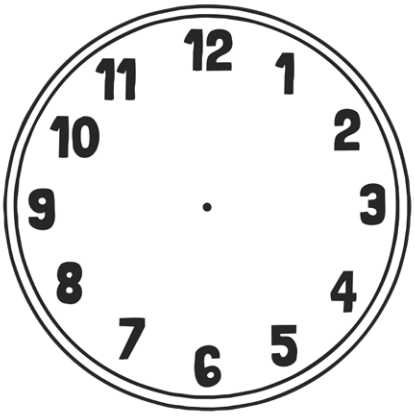

6 o'clock

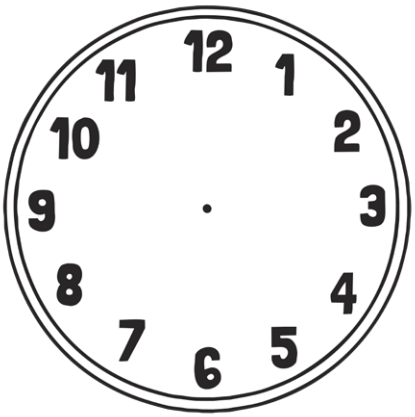

half past 10

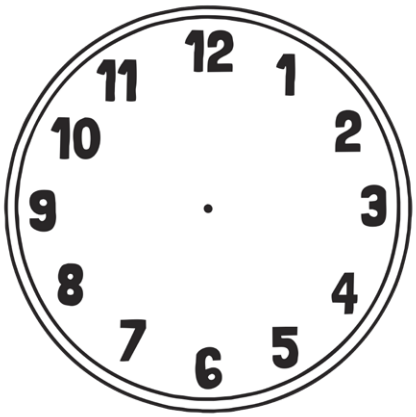

half past 9

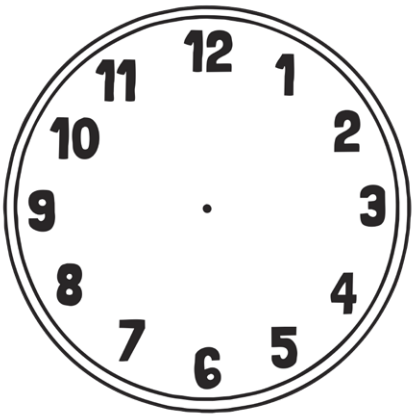

4 o'clock

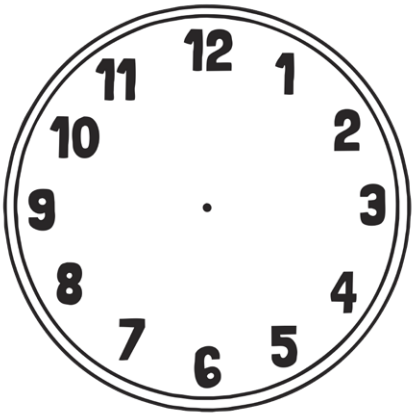

8 o'clock

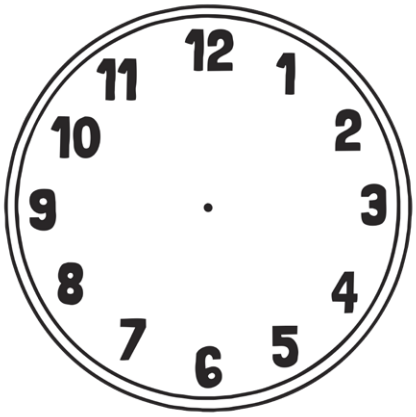

half past 5

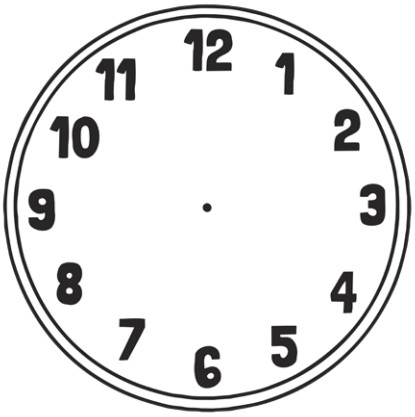

3 o'clock

Draw the clock hands to show the times.

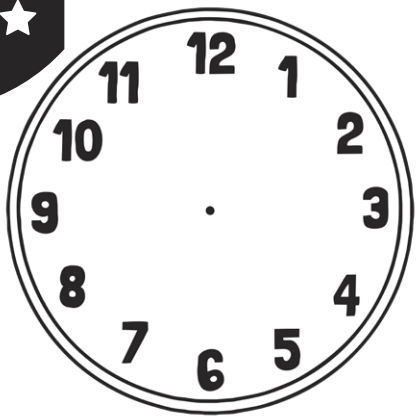

7 o'clock

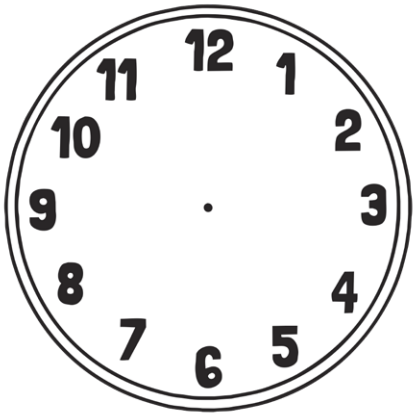

half past 11

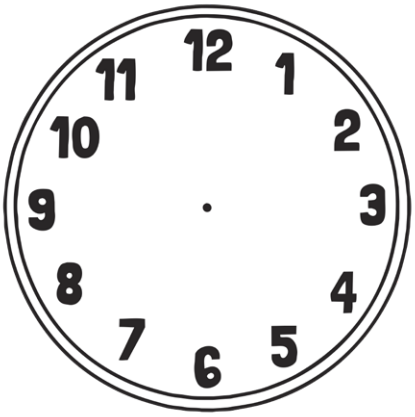

half past 2

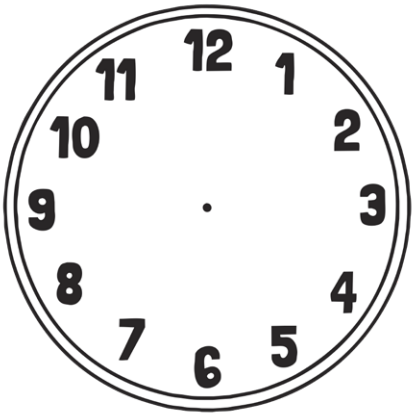

5 o'clock

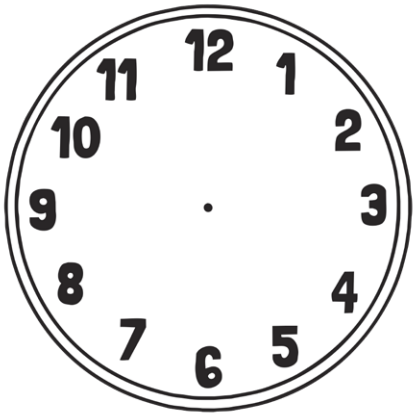

9 o'clock

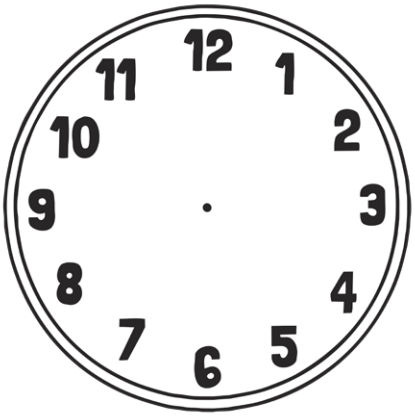

half past 4

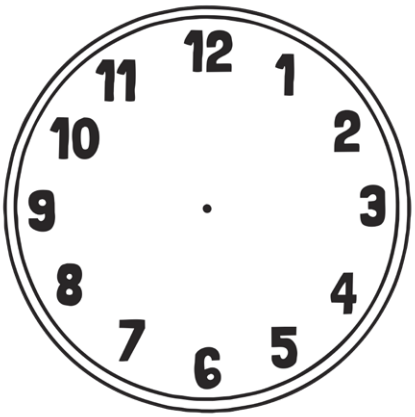

12 o'clock

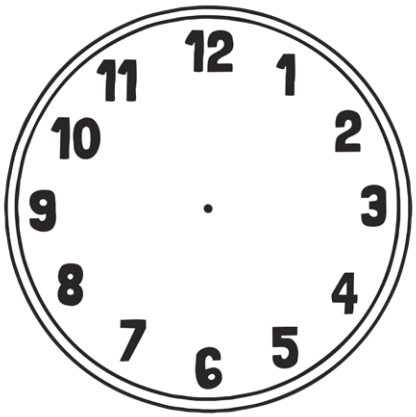

half past 1

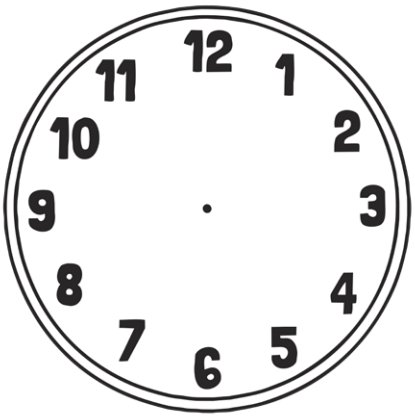

half past 6

Clock Hands **Answers**

I can draw hands on a clock to show o'clock times and half past times.

Draw the clock hands to show the times.

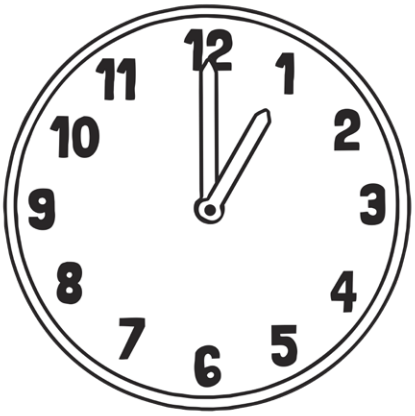

1 o'clock

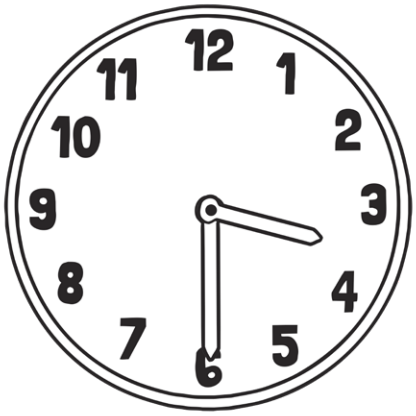

half past 3

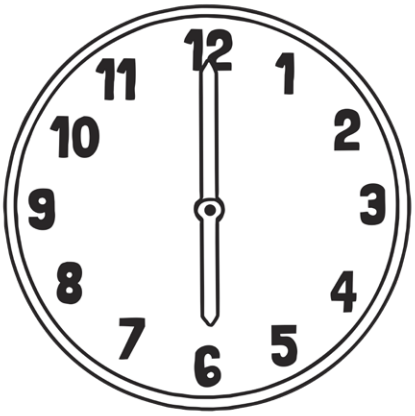

6 o'clock

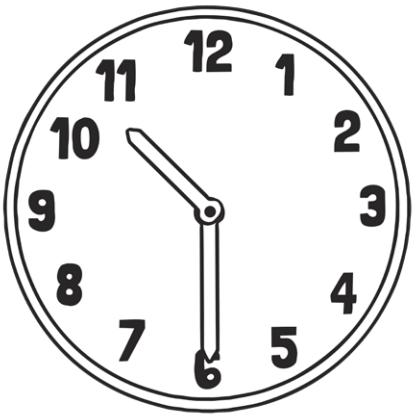

half past 10

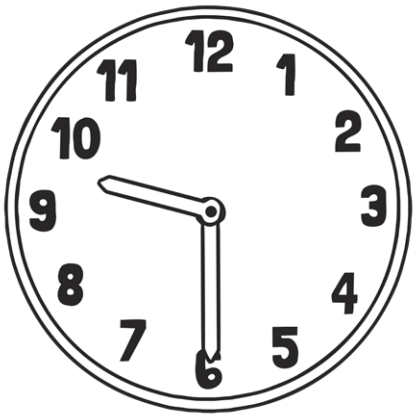

half past 9

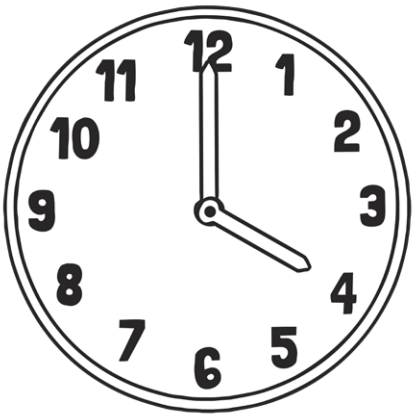

4 o'clock

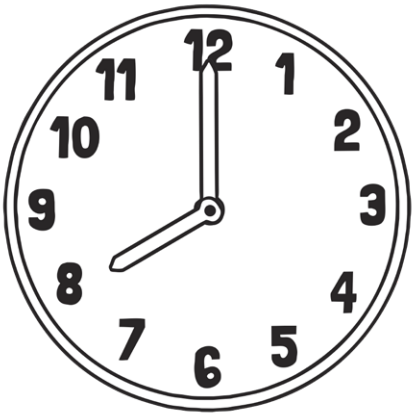

8 o'clock

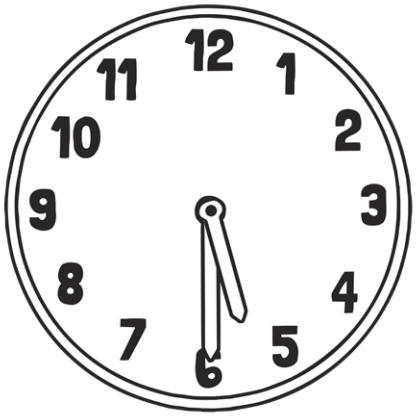

half past 5

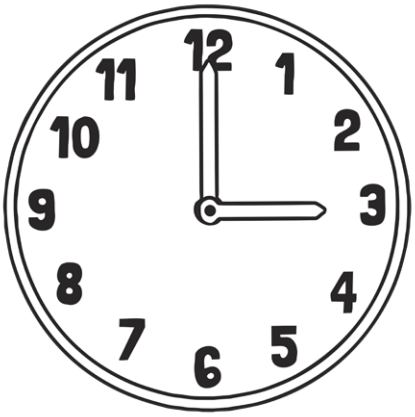

3 o'clock

Draw the clock hands to show the times.

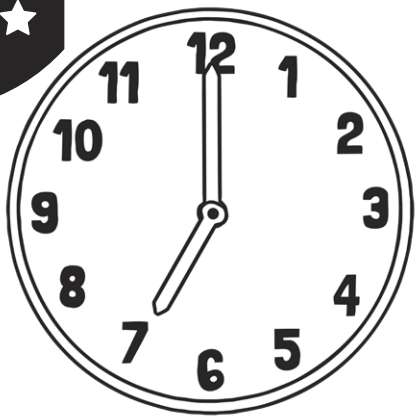

7 o'clock

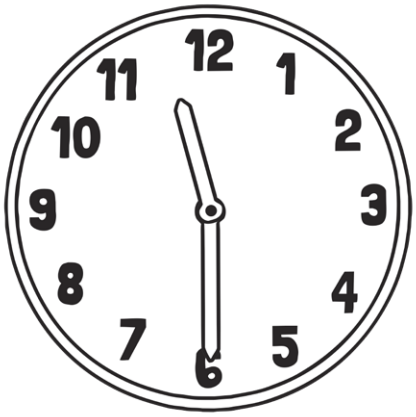

half past 11

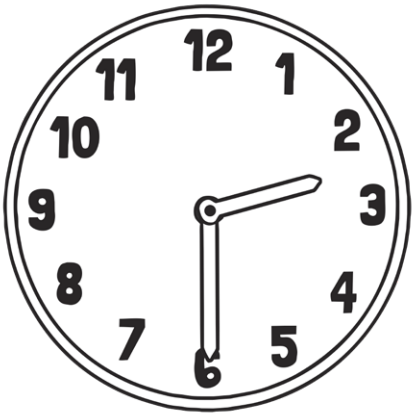

half past 2

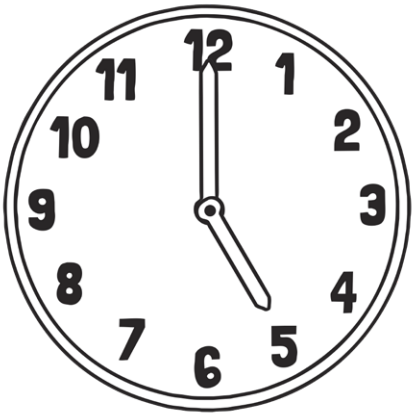

5 o'clock

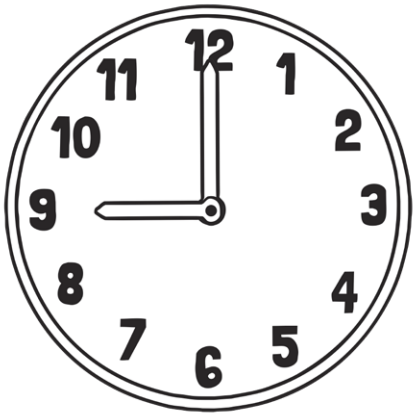

9 o'clock

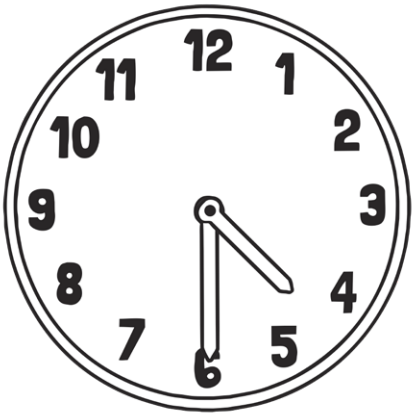

half past 4

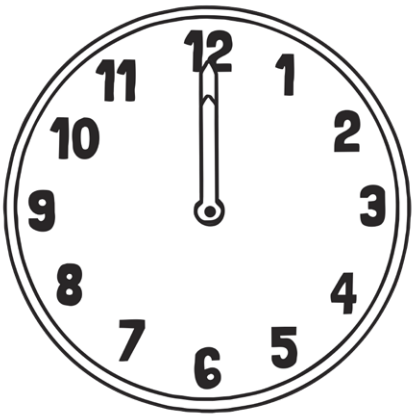

12 o'clock

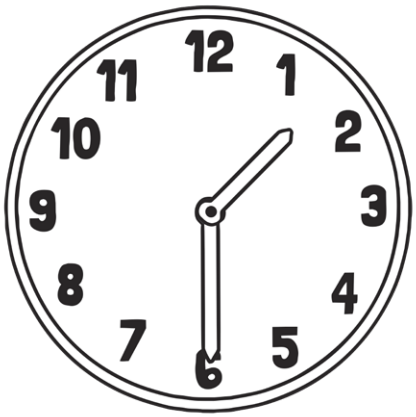

half past 1

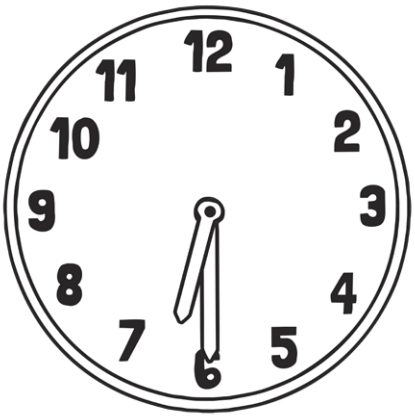

half past 6

Clock Hands

I can draw hands on a clock to show o'clock times and half past times.

Draw the clock hands to show the times.

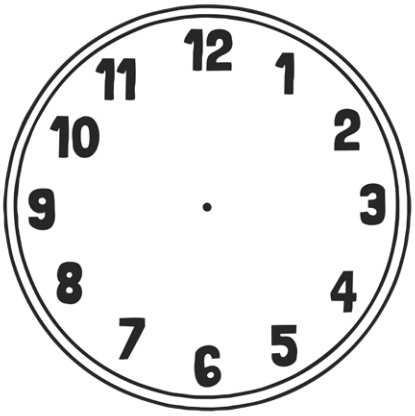

half past 7

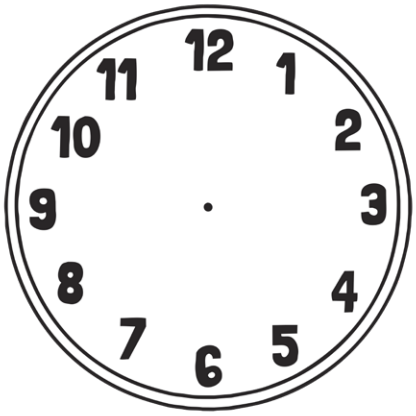

half past 10

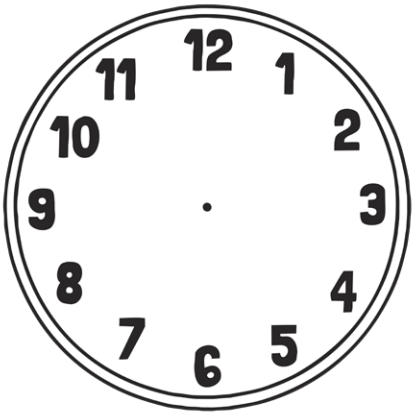

half past 12

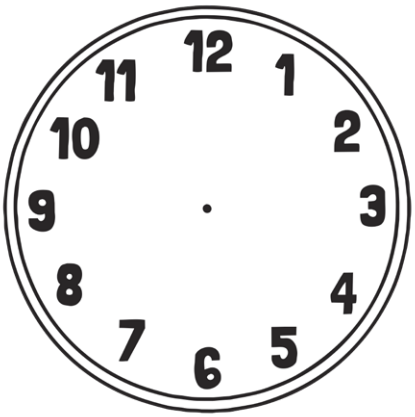

5 o'clock

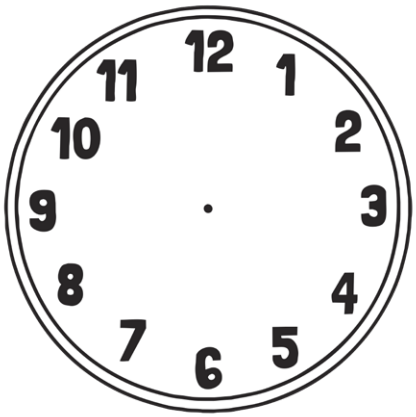

4 o'clock

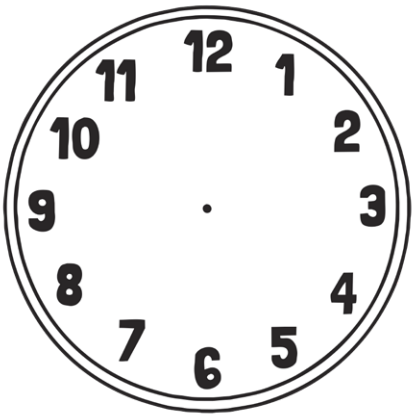

half past 9

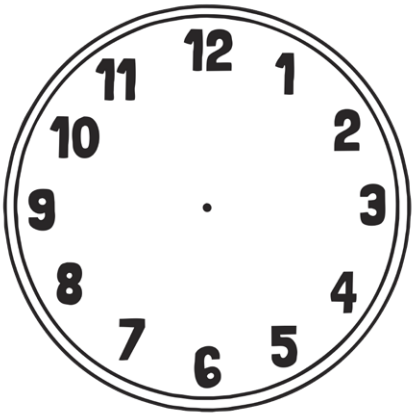

7 o'clock

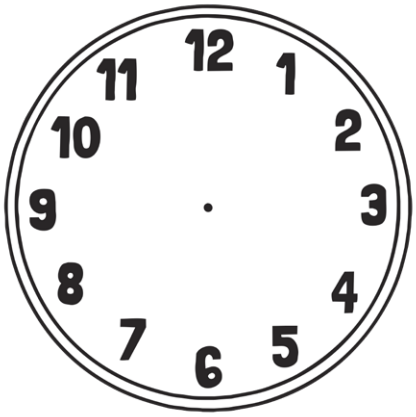

half past 4

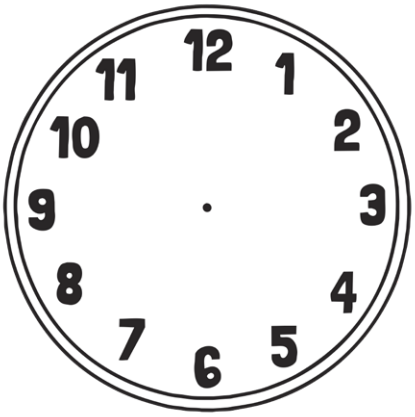

8 o'clock

Draw the clock hands to show the times.

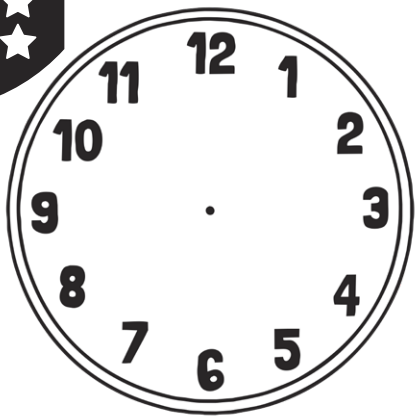

half past 8

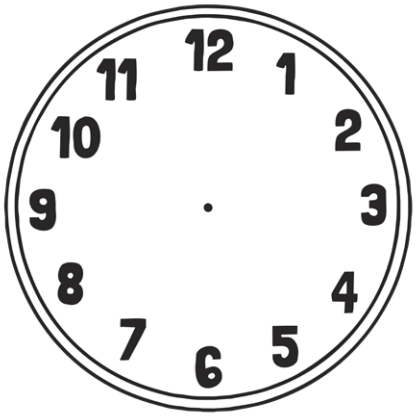

2 o'clock

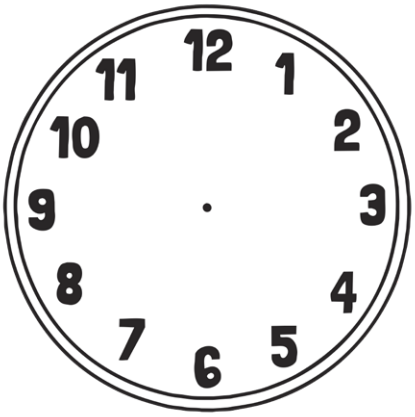

6 o'clock

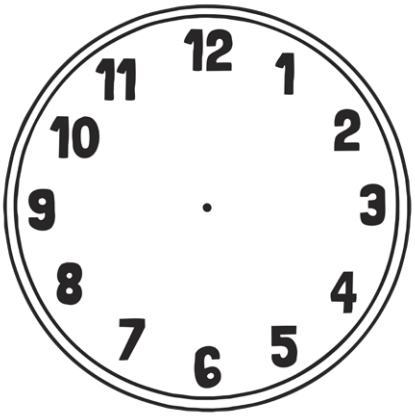

half past 11

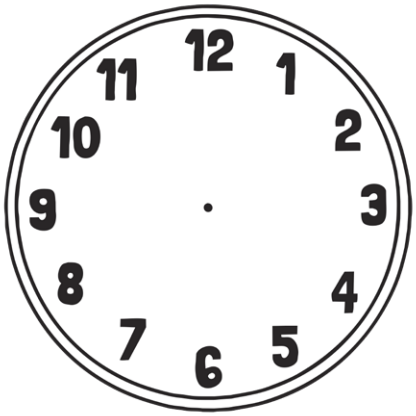

half past 3

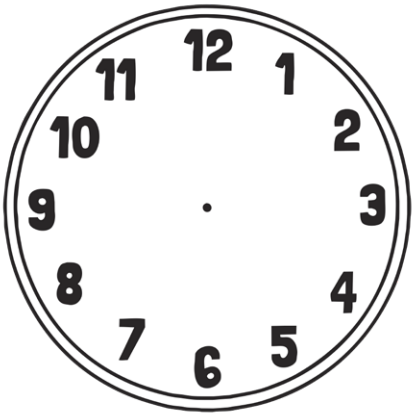

3 o'clock

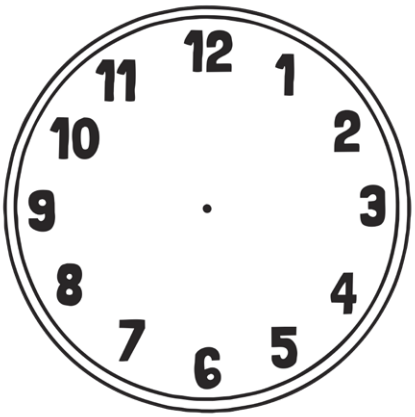

9 o'clock

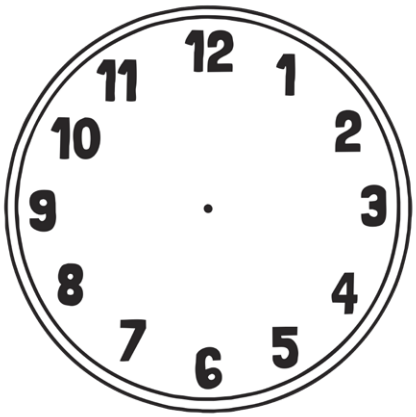

11 o'clock

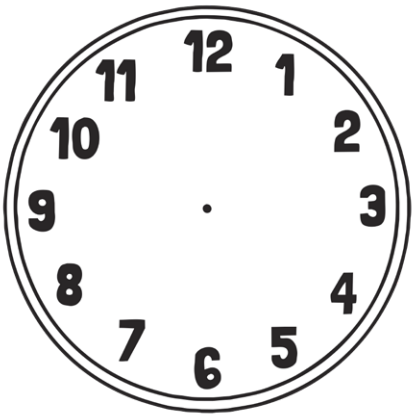

half past 1

Now colour the o'clock times blue and the half past times yellow.

Clock Hands **Answers**

I can draw hands on a clock to show o'clock times and half past times.

Draw the clock hands to show the times.

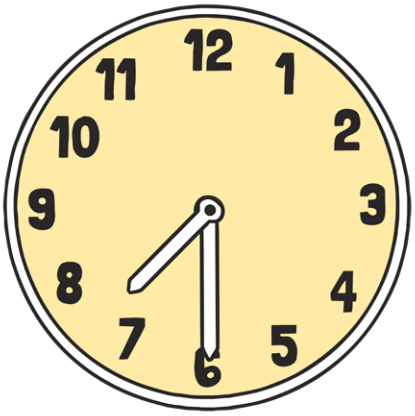

half past 7

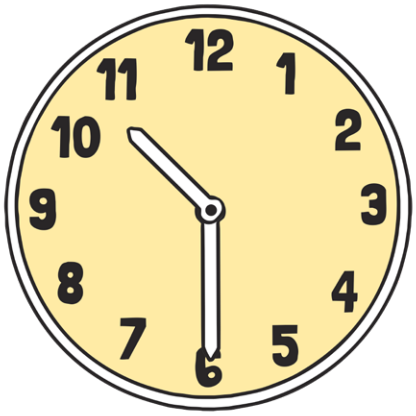

half past 10

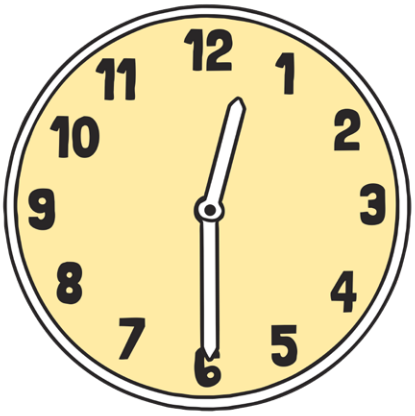

half past 12

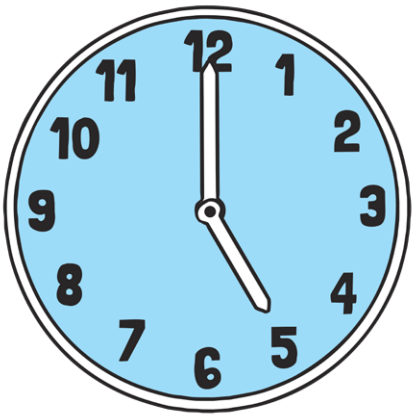

5 o'clock

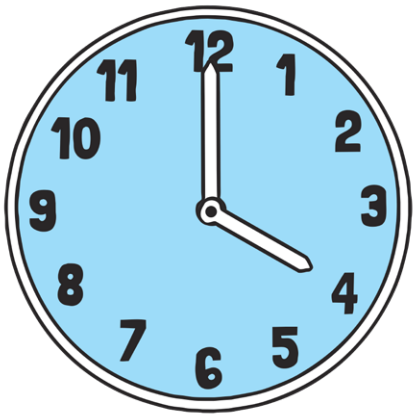

4 o'clock

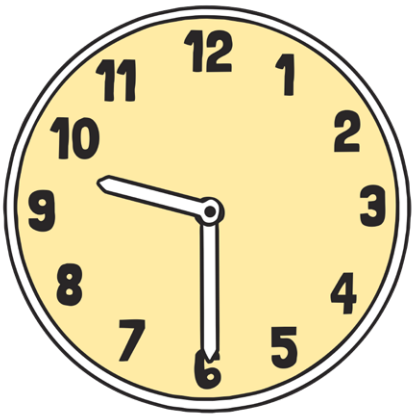

half past 9

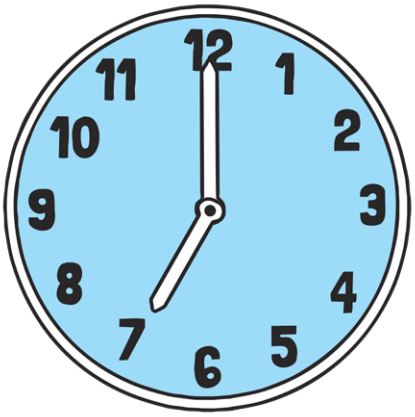

7 o'clock

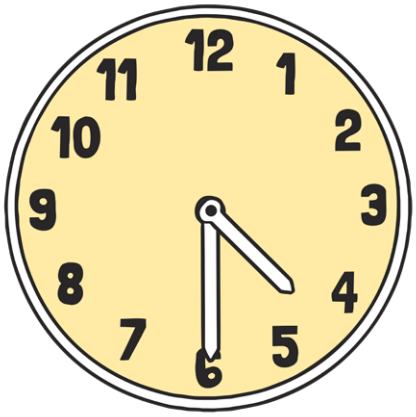

half past 4

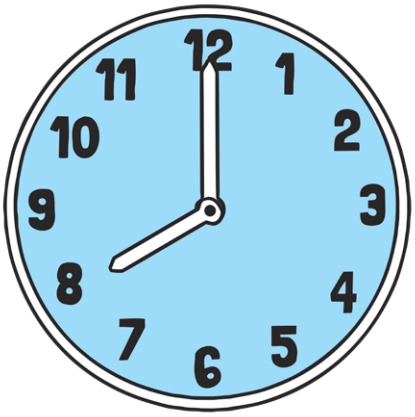

8 o'clock

Draw the clock hands to show the times.

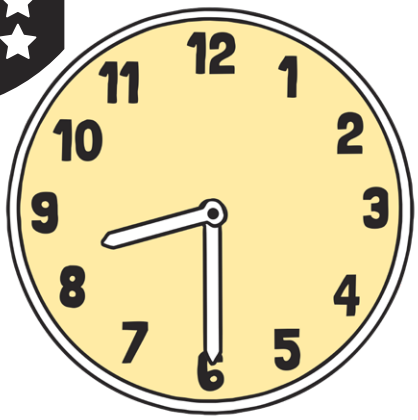

half past 8

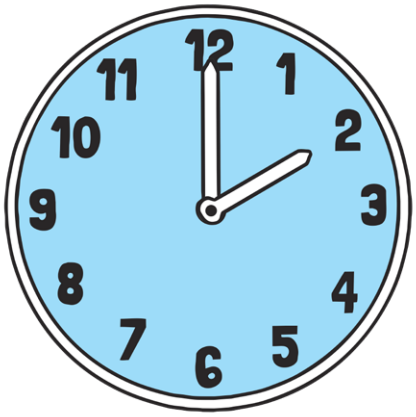

2 o'clock

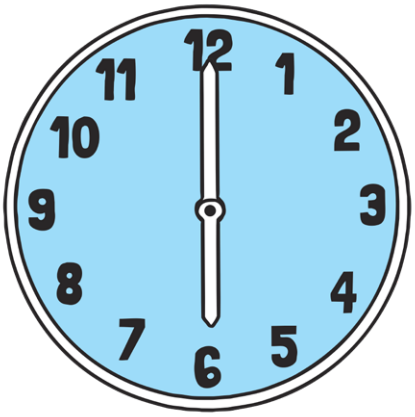

6 o'clock

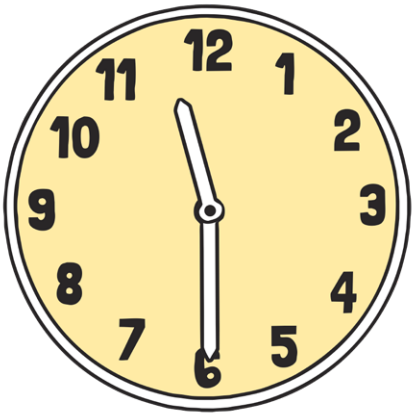

half past 11

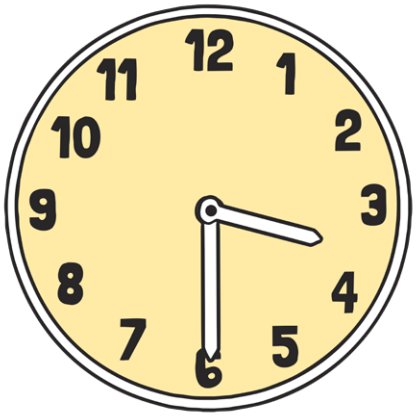

half past 3

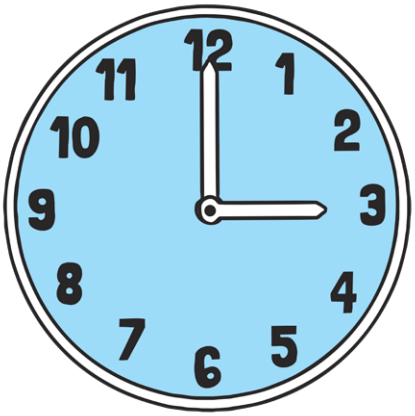

3 o'clock

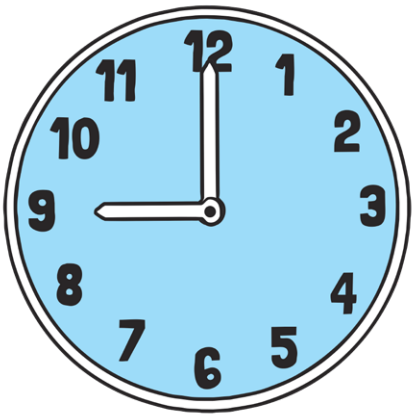

9 o'clock

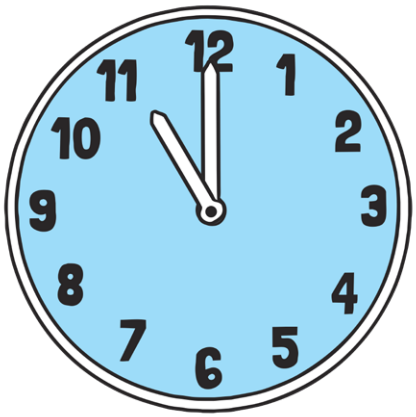

11 o'clock

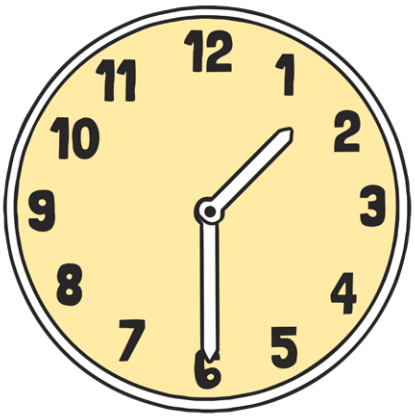

half past 1

Now colour the o'clock times blue and the half past times yellow.