Time Tales

To know the number of minutes in an hour and the number of hours in a day.

Estimate how long you think each one of these activities would take to do. Remember to write your estimation in minutes, hours or days. The first one has been done for you.

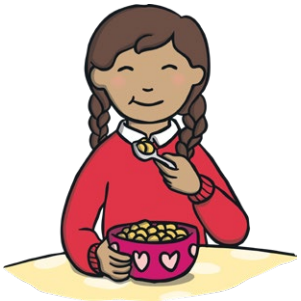	5 minutes
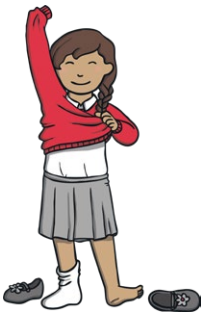	
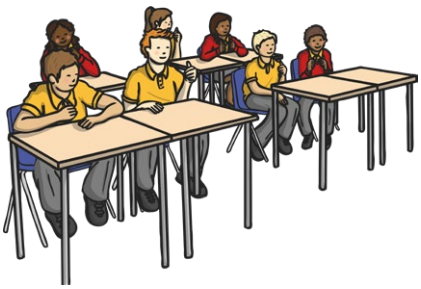	
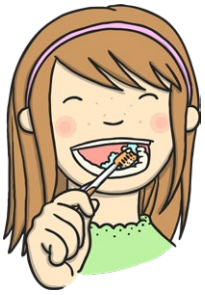	

Time Tales

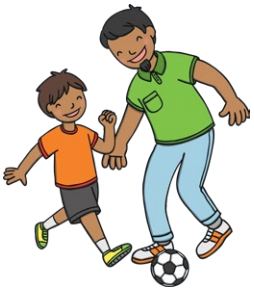	
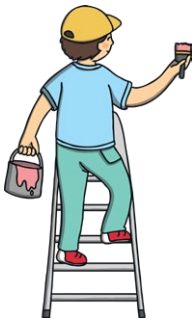	
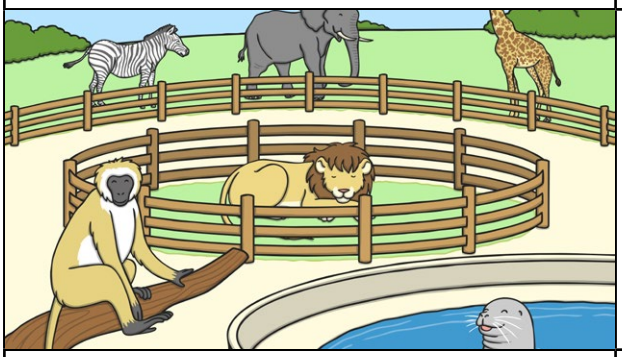	
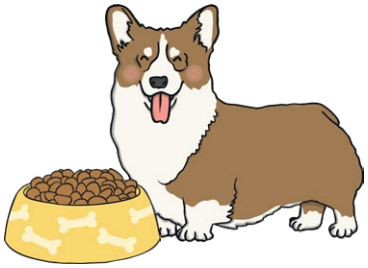	
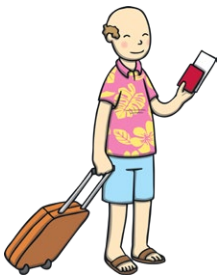	

Time Tales

To know the number of minutes in an hour and the number of hours in a day.

Charlie has estimated how long each of these activities will take him. Circle 'yes' or 'no' to show whether you think it is a good estimation. If you circle no, estimate how long you think it will take.

Activity	Charlie's Estimation	Is It Accurate?	Your Estimation
eat breakfast 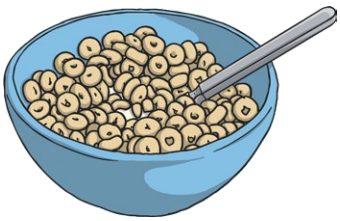	30 seconds	yes or no	
get washed and dressed 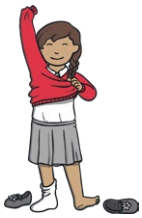	half an hour	yes or no	
maths lesson 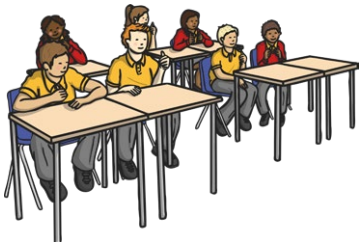	60 seconds	yes or no	
brush your teeth 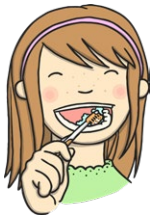	2 hours	yes or no	

Time Tales

play football 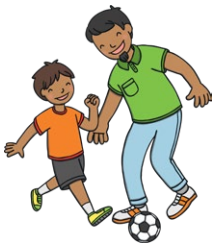	1 hour	yes or no	
paint a house 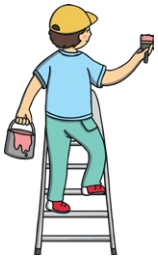	2 minutes	yes or no	
go to the zoo 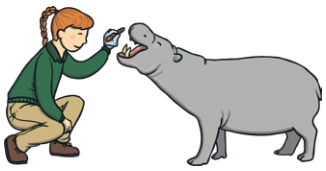	4 hours	yes or no	
feed the dog 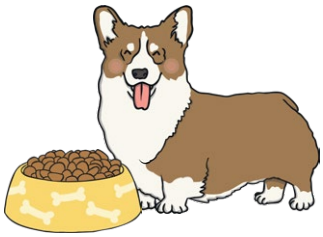	1 hour	yes or no	
go on holiday 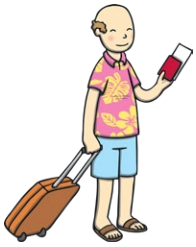	7 minutes	yes or no	