MEASURE MASS IN GRAMS

White Rose Maths

GET READY

White Rose Maths

1) How do you spell 15 ?

2) What number comes next? 22, 23, __

3) What is this called? 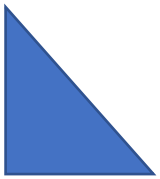

4)

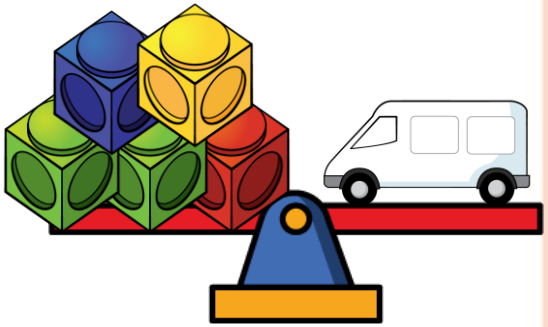

The van's mass is __ cubes

1) How do you spell 15 ? fifteen

2) What number comes next? 22, 23, 24

3) What is this called? 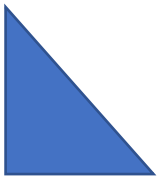 triangle

4)

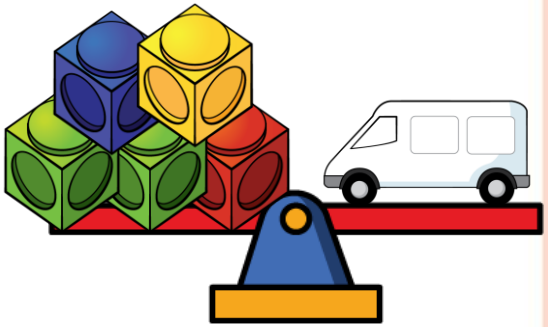

The van's mass is 5 cubes

LET'S LEARN

1 What is the mass of each object?

a)

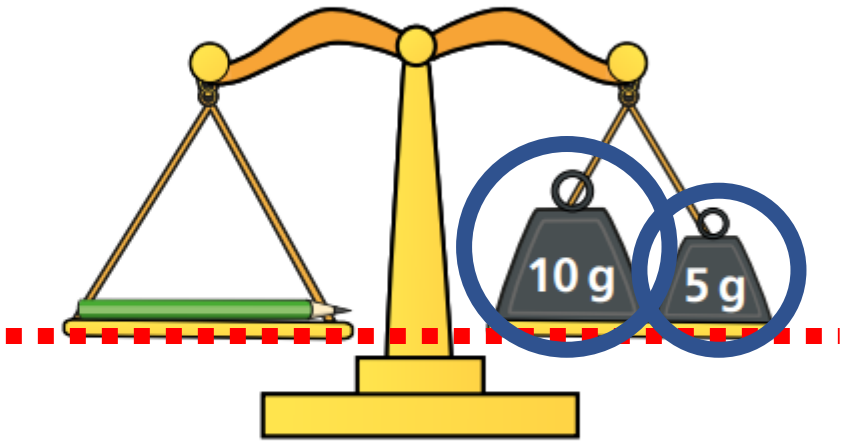

The pencil has a mass of 15 g.

Have a think

YOUR TURN

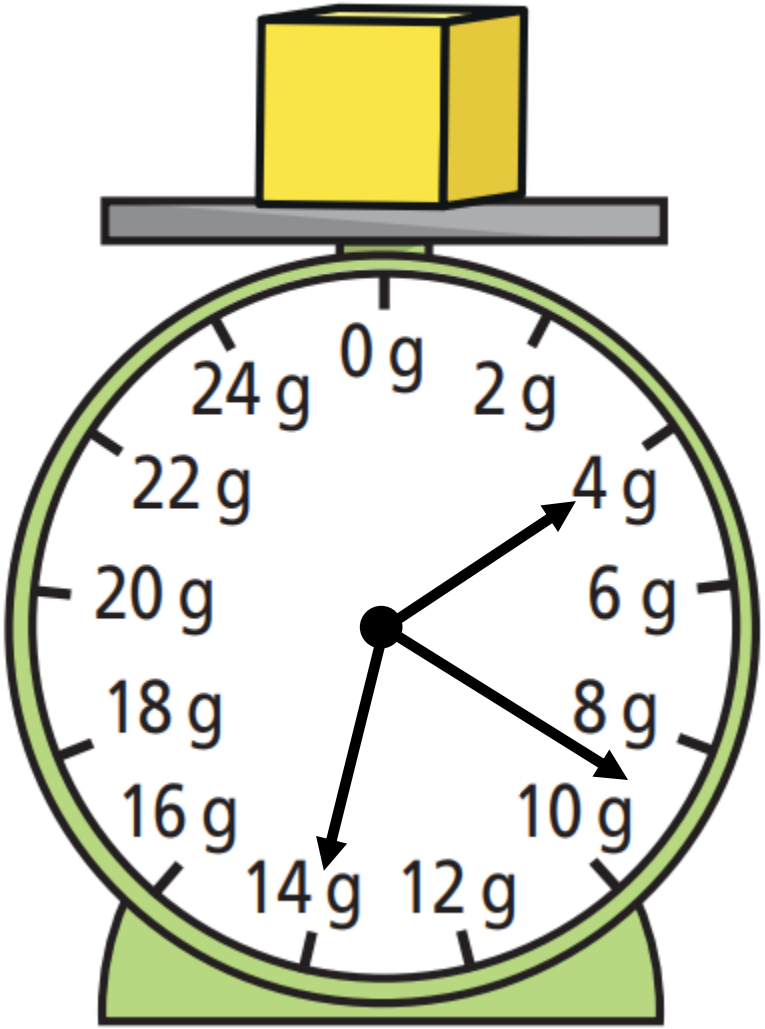

Have a go at questions 1 and 2 on the worksheet

14 g

YOUR TURN

Have a go at questions 3, 4 and 5 on the worksheet

6

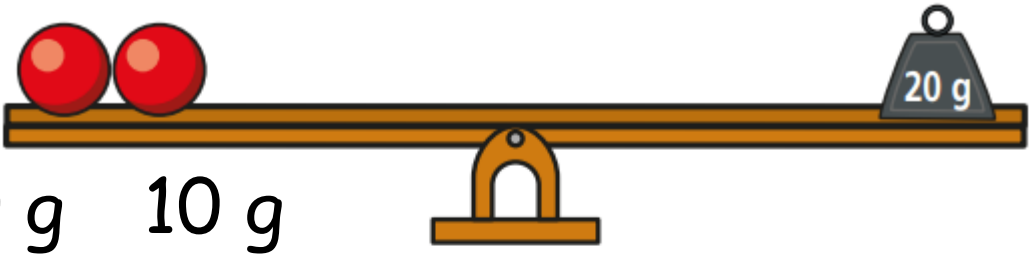

Work out the mass of each 3D shape.

10 g 10 g

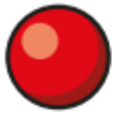 = 10 g

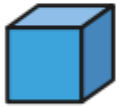 = g

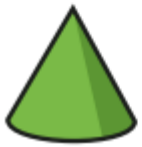 = g

Have a think

YOUR TURN

Have a go at question 6 on the worksheet and then come back

White Rose Maths

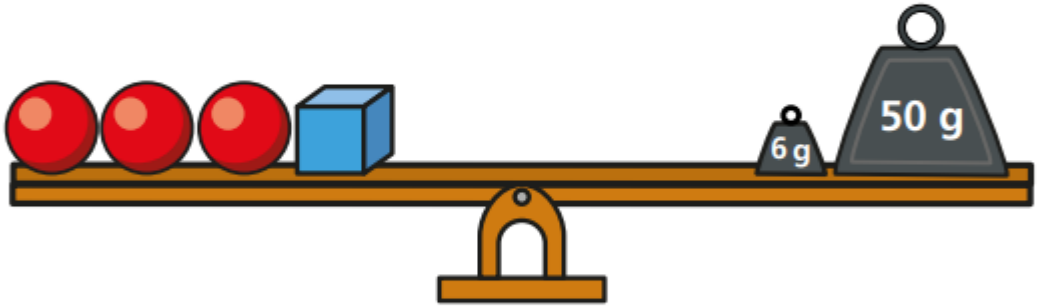

6 Work out the mass of each 3D shape.

$10 + 10 + 30 + \underline{26} = 56$

Have a think

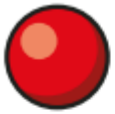 = 10 g

26