MAKE EQUAL GROUPS - GROUPING

GET READY

White Rose Maths

1) What is one more than thirty?

2)

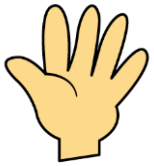

Is your hand longer or shorter than your foot?

3) Let's count in 2s starting at 10 and ending at 20

4) Let's count in 5s starting at 15 and ending at 50

1) What is one more than thirty? 31

2)

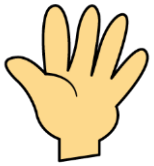

Is your hand longer or shorter than your foot?

shorter

3) Let's count in 2s starting at 10 and ending at 20 10, 12, 14, 16, 18, 20

4) Let's count in 5s starting at 15 and ending at 50 15, 20, 25, 30, 35, 40, 45, 50

LET'S LEARN

Make equal groups of 2

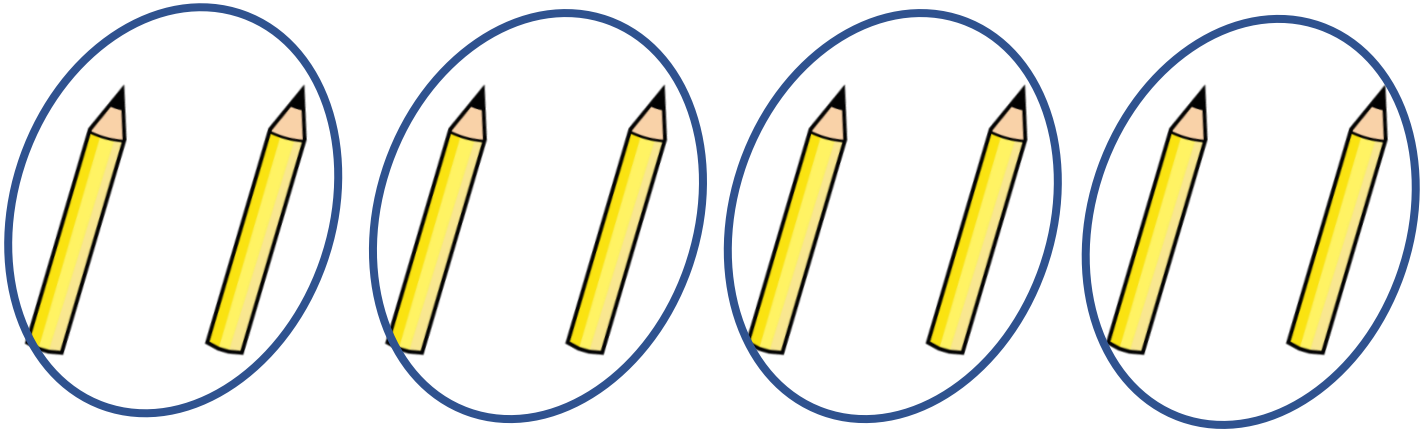

There are 8 pencils altogether.

There are 2 pencils in each group.

There are 4 equal groups of 2 pencils.

Make equal groups of 4

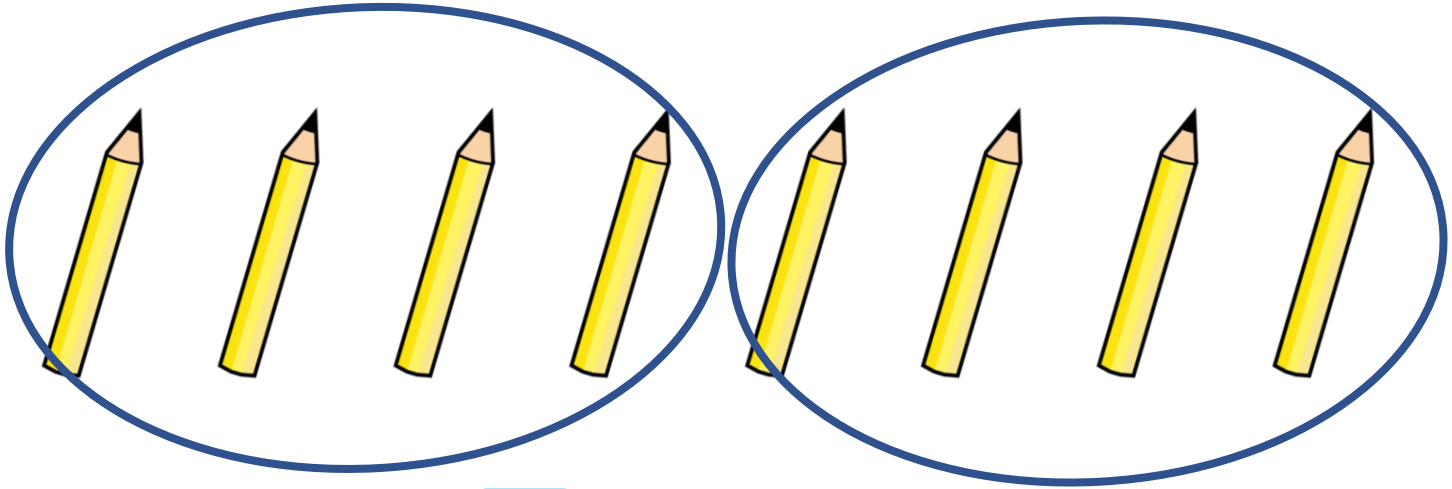

There are 8 pencils altogether.

There are 4 pencils in each group.

There are 2 equal groups of 4 pencils.

YOUR TURN

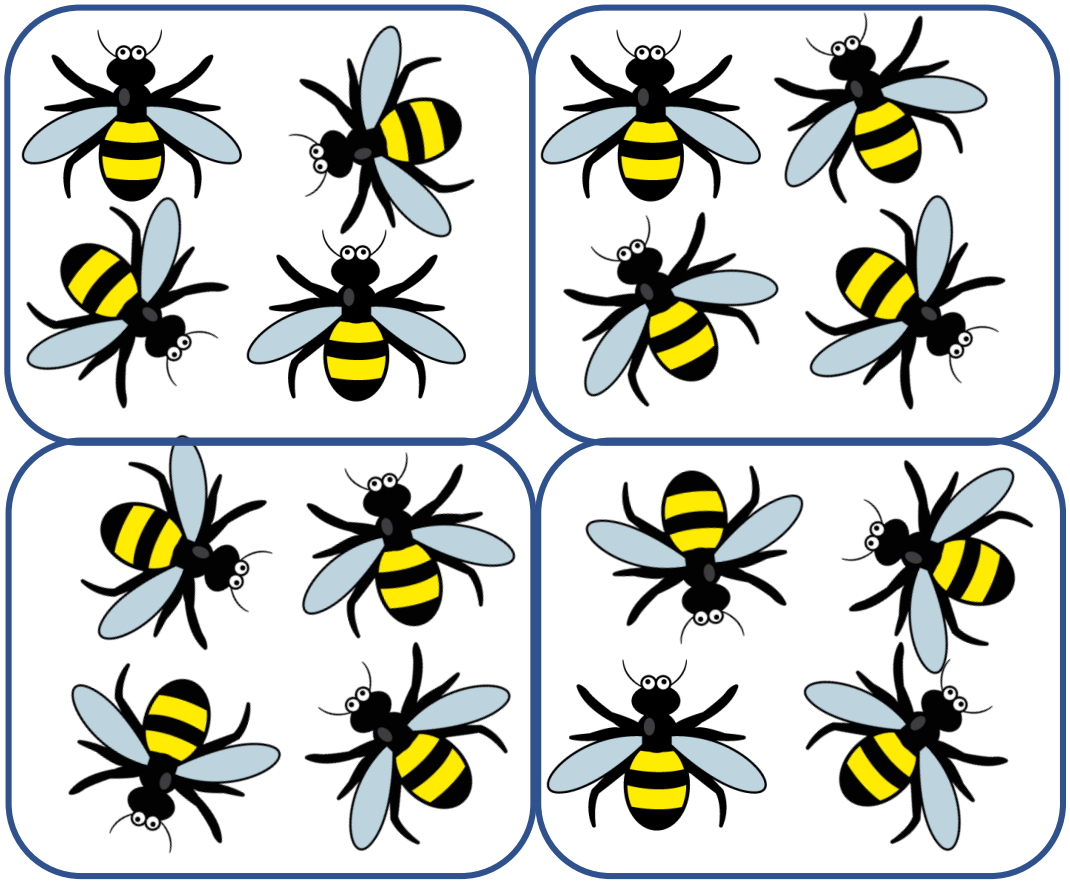

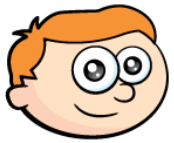

Have a go at questions 1 and 2 on the worksheet

I will try making equal groups of 4

There are 4 equal groups of 4 bees.

Make equal groups of 4

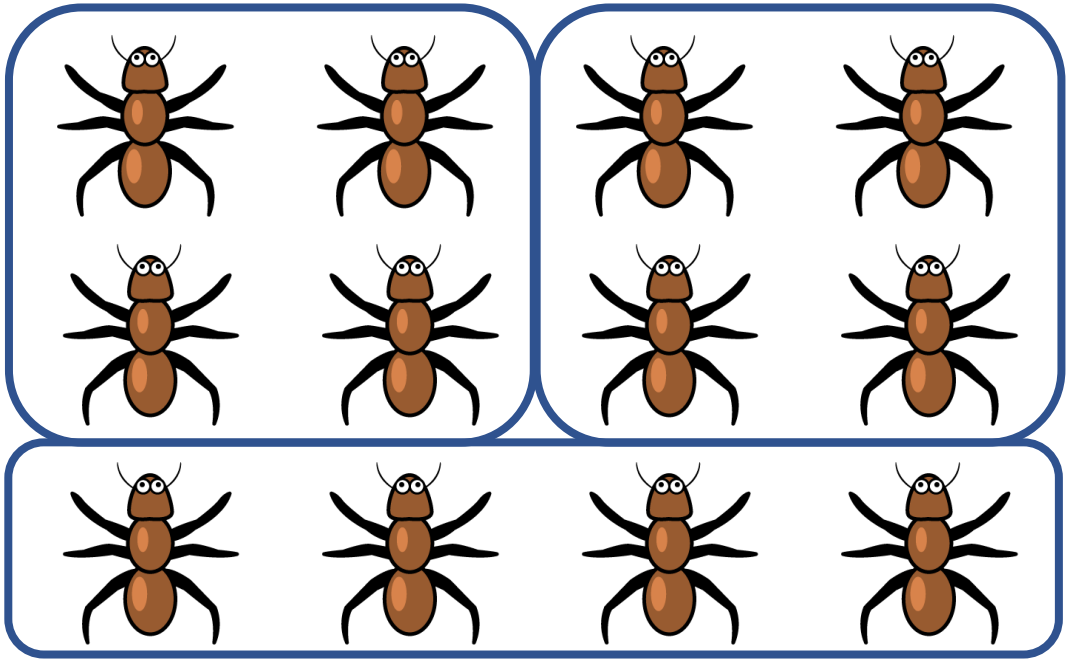

This looks like an array!

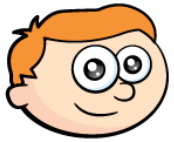

I will try making equal groups of 4

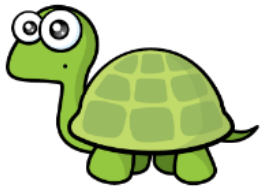

There are 3 equal groups of 4 ants.

Make equal groups of 4

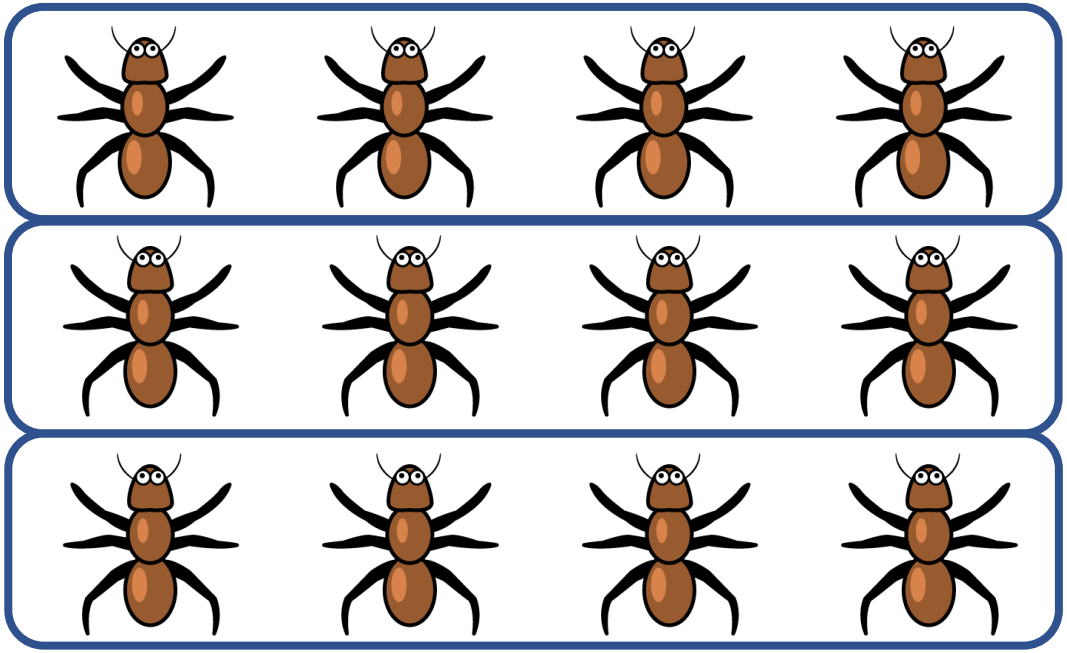

This looks like an array!

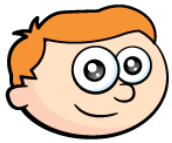

Each row has 4!

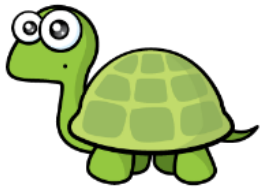

There are 3 equal groups of 4 ants.

Make equal groups of 3

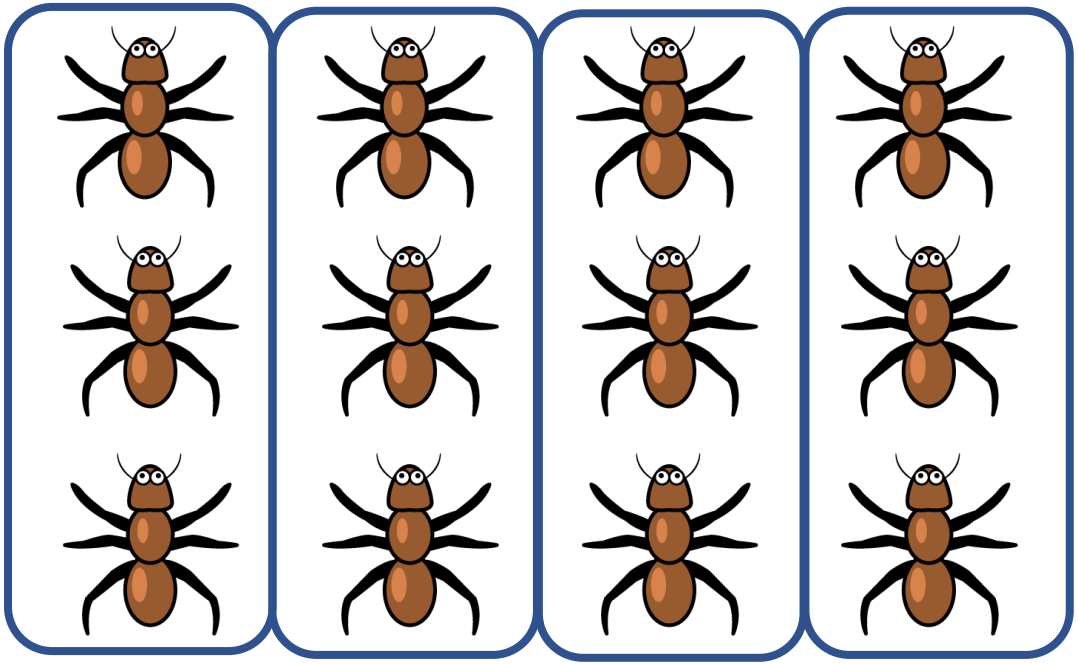

12

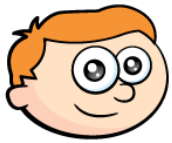

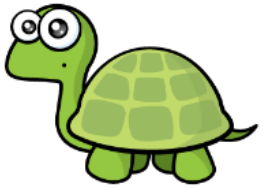

I can use the columns
to make
equal groups of 3!

There are 4 equal groups of 3 ants.

YOUR TURN

Have a go at question 3 on the worksheet

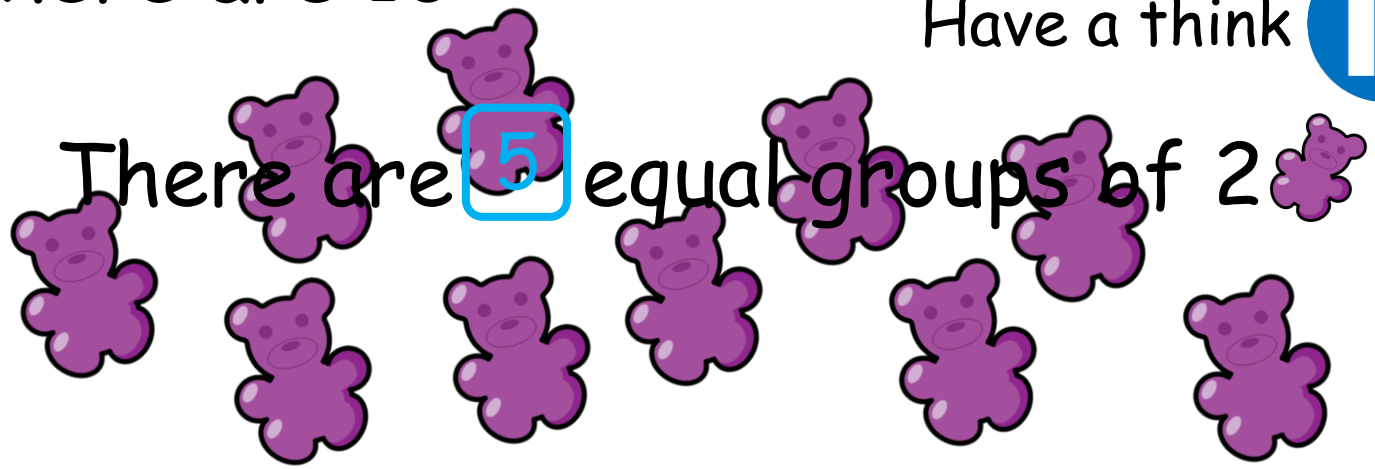

There are 10

Have a think

There are 5 equal groups of 2

Can you make equal groups of 2?

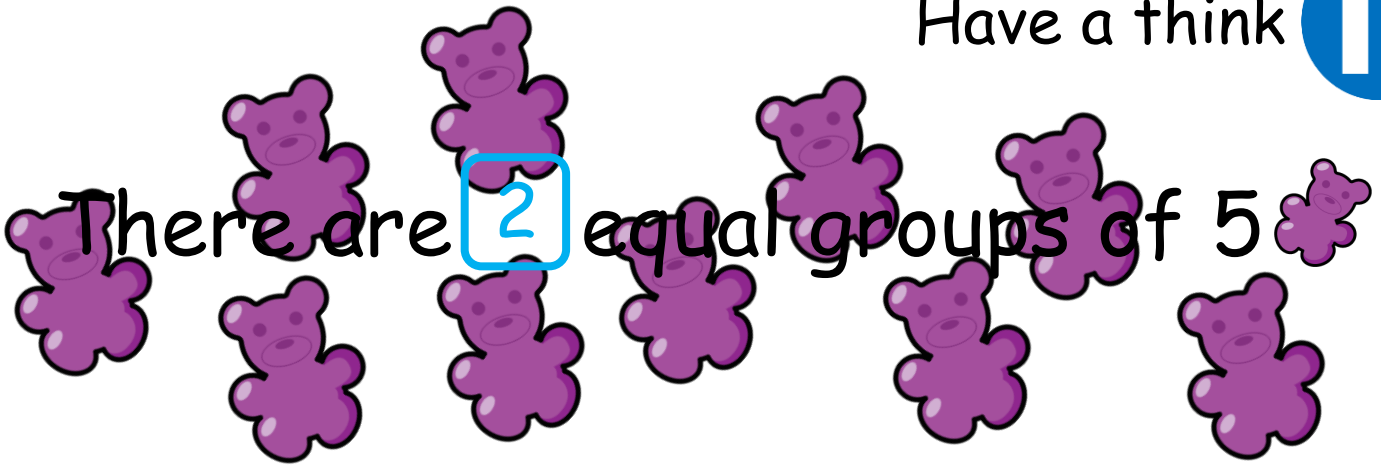

There are 10

Have a think

There are 2 equal groups of 5

Can you make equal groups of 5?

YOUR TURN

Have a go at question 4 on the worksheet