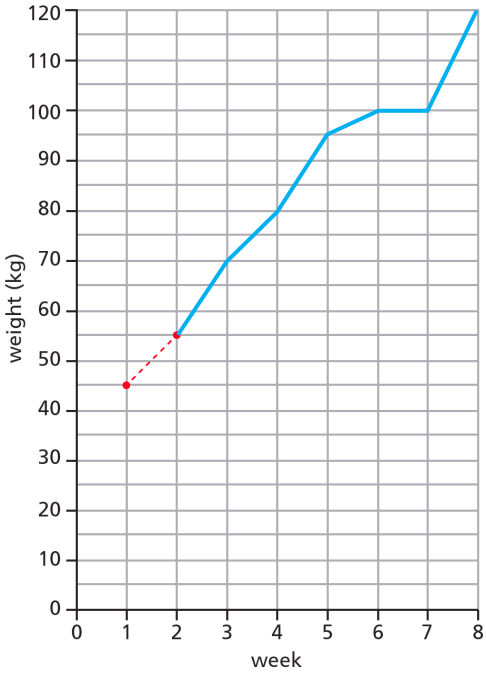
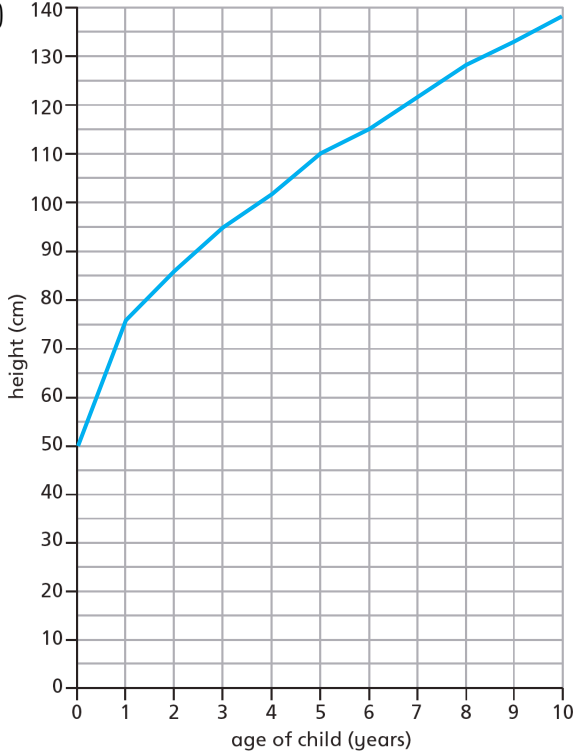
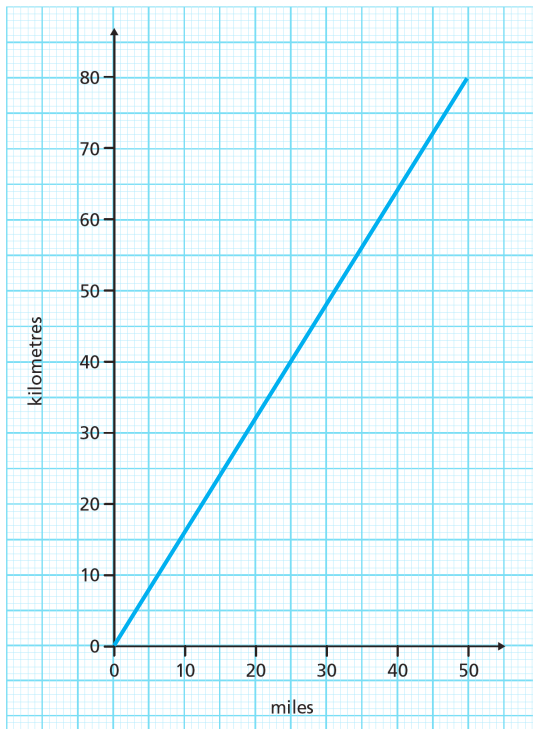
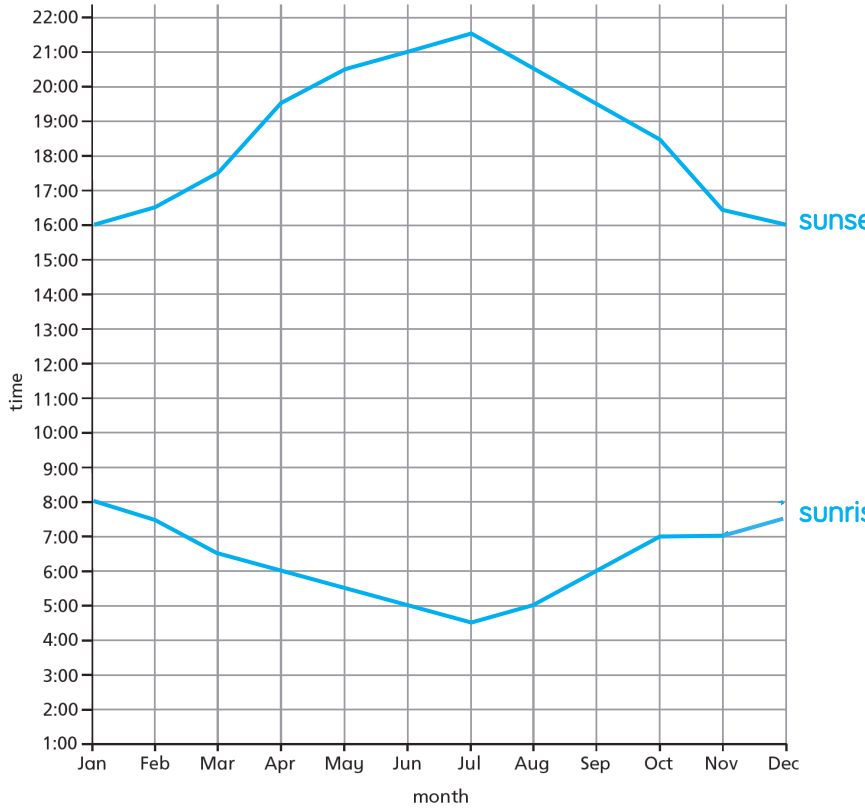


Question	Answer
1	 <p>A line graph showing weight in kilograms over 8 weeks. The vertical axis (y-axis) is labeled 'weight (kg)' and ranges from 0 to 120 in increments of 10. The horizontal axis (x-axis) is labeled 'week' and ranges from 0 to 8. A red dashed line connects the points (1, 45) and (2, 55). A solid blue line continues from (2, 55) through (3, 70), (4, 80), (5, 95), (6, 100), (7, 100), and (8, 120).</p>
2	<p>a)</p>  <p>A line graph showing height in centimeters over 10 years. The vertical axis (y-axis) is labeled 'height (cm)' and ranges from 0 to 140 in increments of 10. The horizontal axis (x-axis) is labeled 'age of child (years)' and ranges from 0 to 10. A solid blue line starts at (0, 50) and passes through (1, 75), (2, 85), (3, 95), (4, 102), (5, 110), (6, 115), (7, 122), (8, 130), and (10, 140).</p> <p>b) 125 cm Looked at the value on the line for the age halfway between 7 and 8.</p>

Question	Answer
3	<p>a) </p> <p>b) 24 km</p> <p>c) 37.5 miles</p>

4	 <p>sunrise</p> <p>sunset</p>
---	---