Making shapes

1 Draw a shape with the given area.

a) area = 7 squares

e.g.

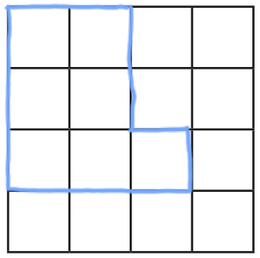

b) area = 13 squares

e.g.

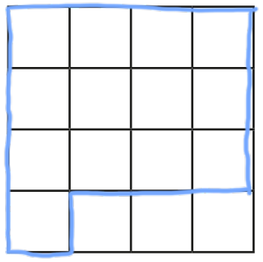

2 **a)** Draw two different shapes, each with an area of 8 squares.

e.g

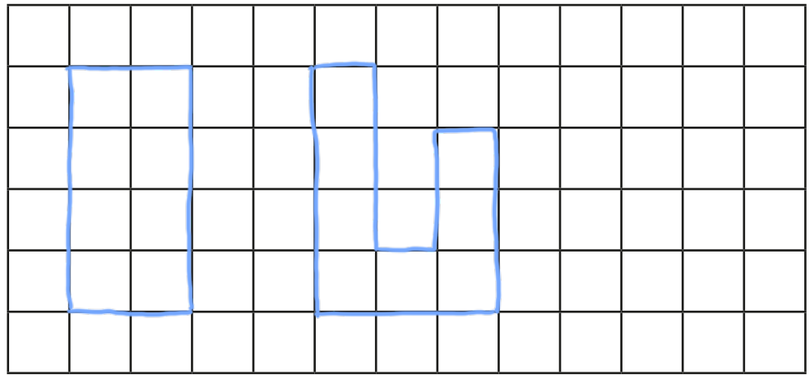

3 Shade more squares to make the area 11 squares.

e.g

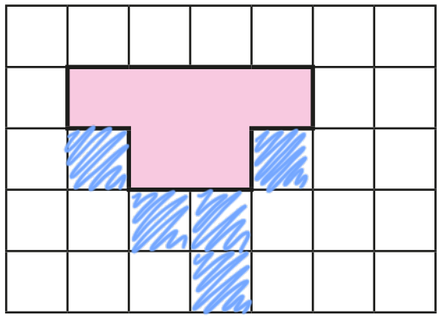

4 Amir has created a shape.

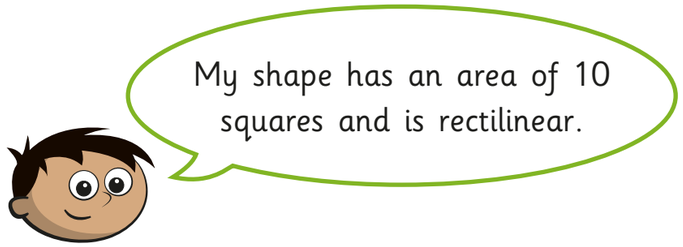

Tick the shapes that Amir could have made.

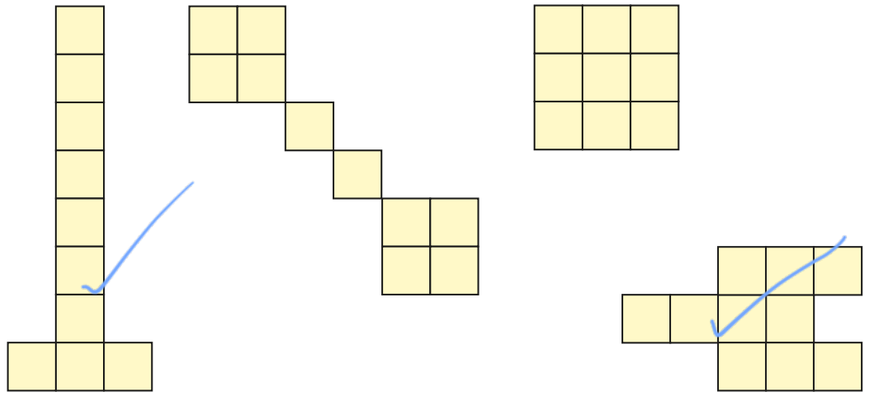

5

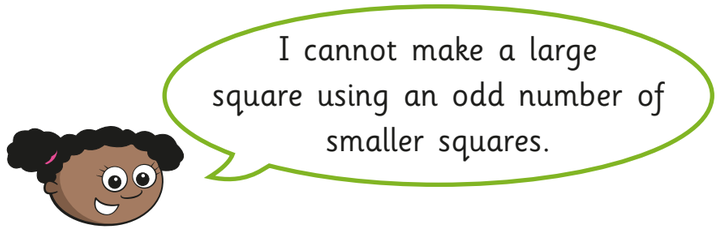

Do you agree with Whitney? No

Draw a picture to support your answer.

e.g

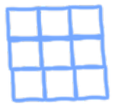

© White Rose Maths 2019

6

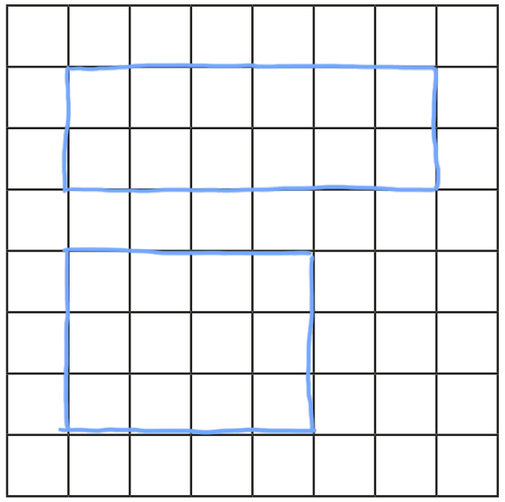

Draw two different rectangles, each with an area of 12 squares.

7

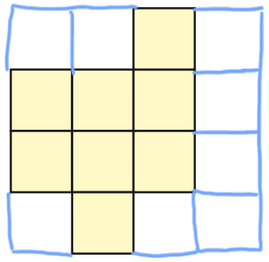

a) Add squares to this shape to make it into a square.

b) What is the area of the square you have made?

16 squares

c) How could you make a larger square?

How many more squares do you need to add?

Show your working.

9

8

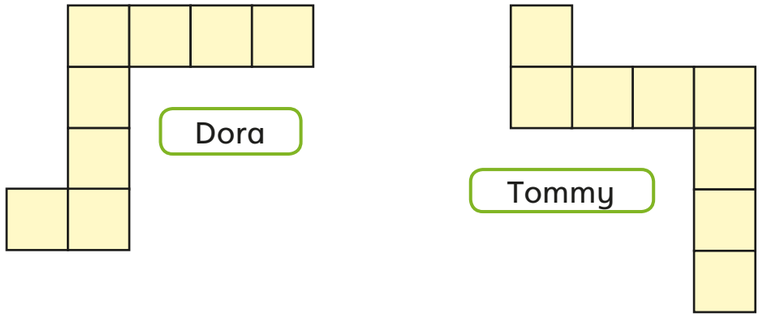

Dora and Tommy have drawn rectilinear shapes.

Tommy says he has made a different shape with the same area.

Do you agree with Tommy? NO

Explain your answer.

9

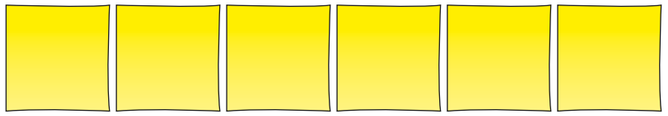

Use six square sticky notes or square shapes.

Make as many different rectilinear shapes with the squares as you can.

Draw some of your shapes.

e.g.

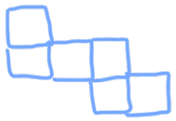

Compare answers with a partner.

© White Rose Maths 2019